Position and Ordinal Numbers

EXERCISE 1

Date: _____

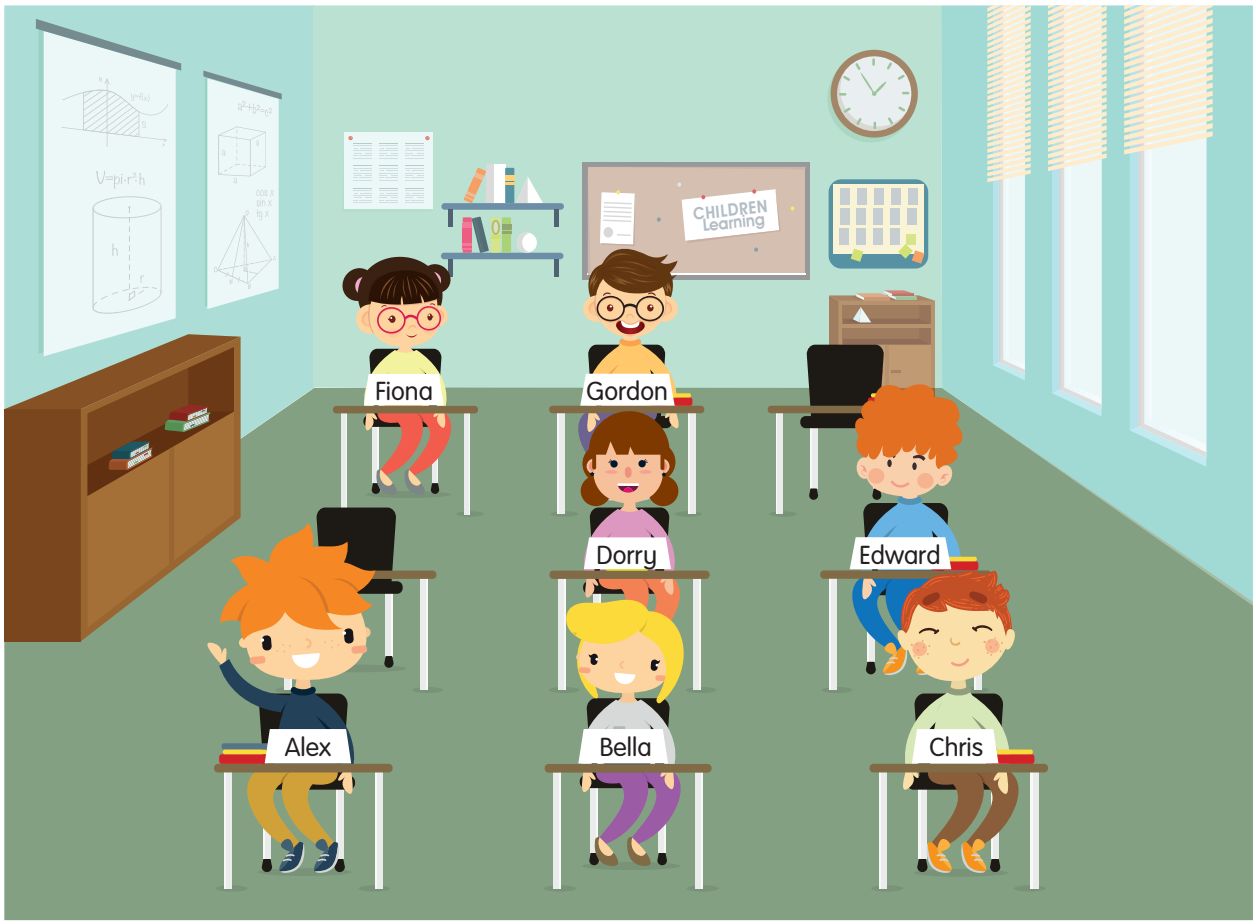

Look at the picture below. Using the words provided, fill in the blanks with the correct answers.

in front of | behind | next to | between

1. Edward is sitting ___behind___ Chris.
2. Alex is sitting ___in front of___ Fiona.
3. Edward is sitting ___next to___ Dorry.
4. Bella is sitting ___between___ Alex and Chris.
5. Chris is sitting ___next to___ Bella.
6. Dorry and Bella are sitting ___in front of___ Gordon.

Self-Assessment ✓

I've got it !

I need more practice.

I'm confused.

EXERCISE 2

Date: _____

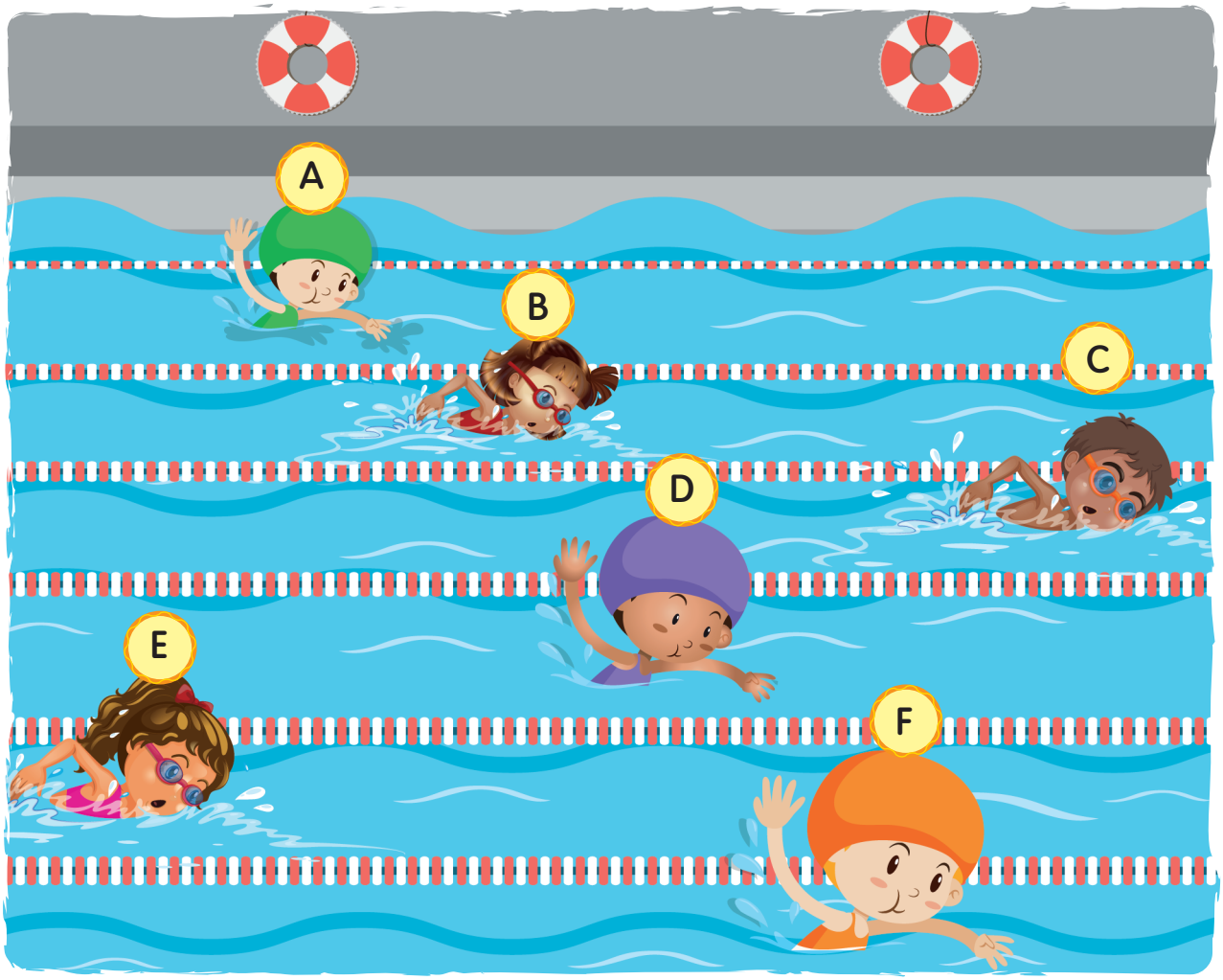

Look at the picture below and fill in the blanks with the correct answers.

Self-Assessment

I've got it !

I need more practice.

I'm confused.

1. ____E____ is last.

2. ____B____ is between A and D.

3. ____D____ is just after F.

4. C is the ____first____.

5. D is just before ____B____.

EXERCISE 3

Date: _____

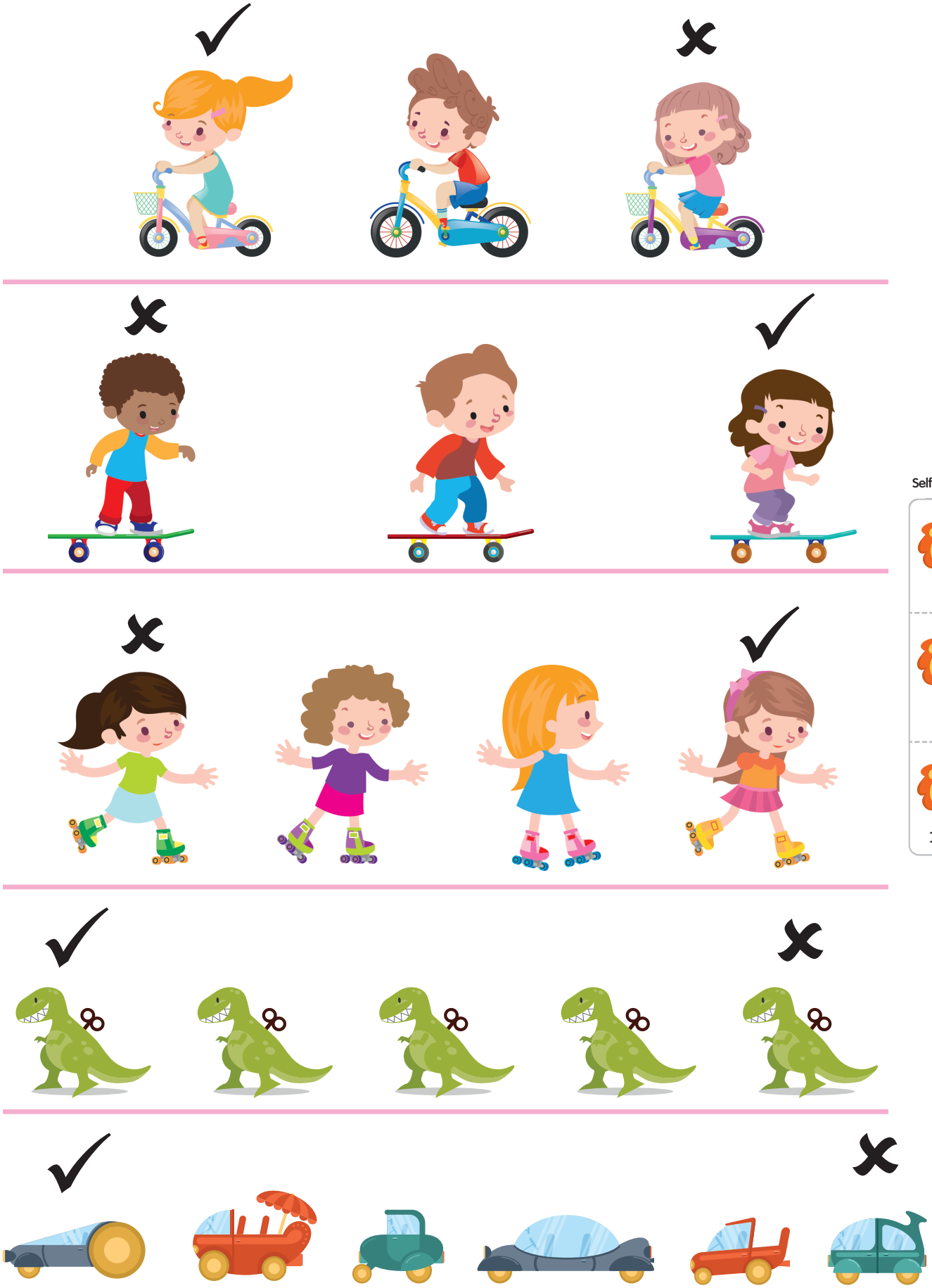

Look at each of the pictures below. Put a tick (✓) above the first and a cross (×) above the last.

Self-Assessment ✓

I've got it !

I need more practice.

I'm confused.

EXERCISE 4

Date: _____

Circle the correct animals in each group.

Circle all the dogs facing left.

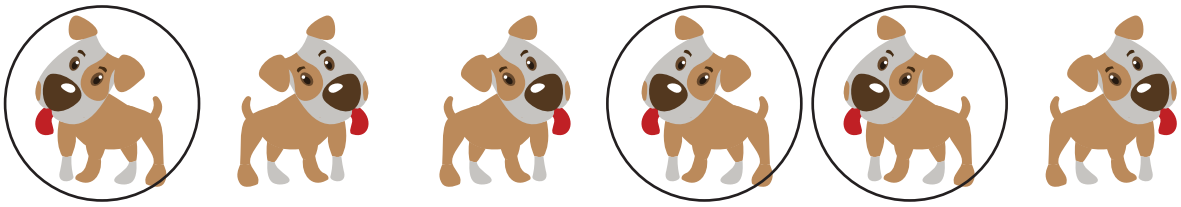

Circle all the cats facing right.

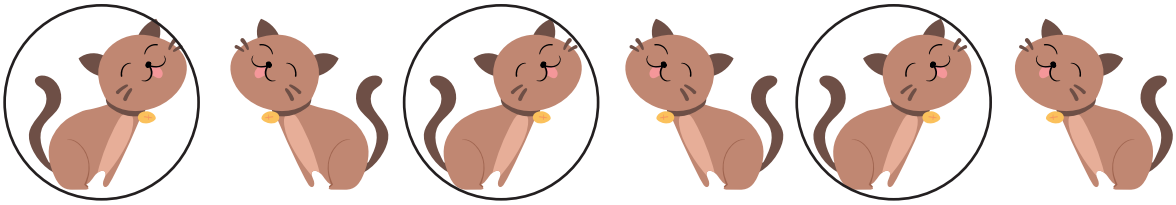

Circle all the fish facing right.

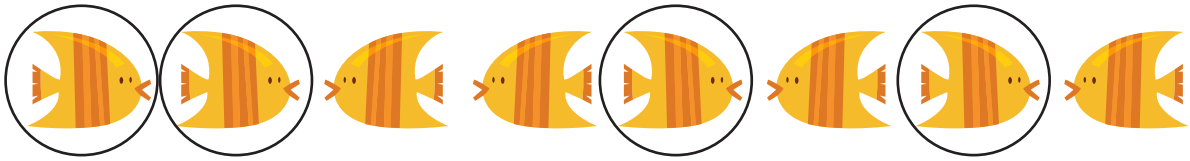

Circle all the deer facing left.

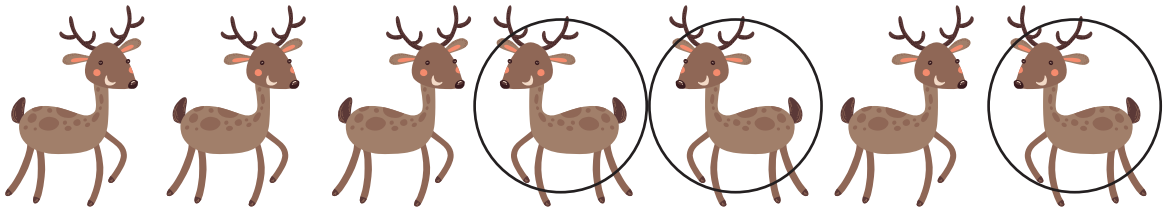

Circle all the chickens facing left.

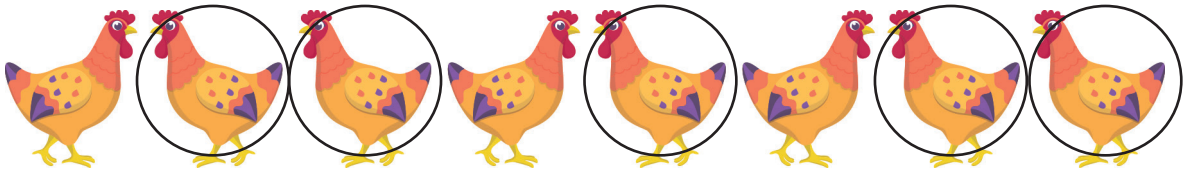

Circle all the birds facing right.

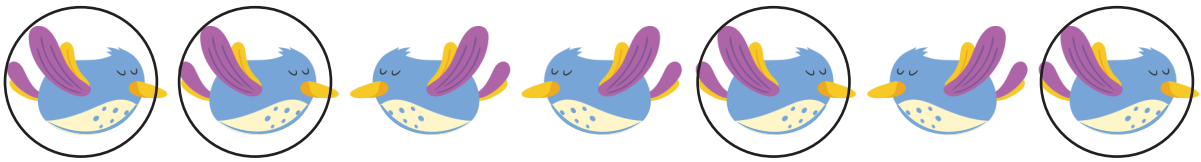

Self-Assessment

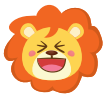

I've got it !

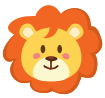

I need more practice.

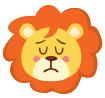

I'm confused.

EXERCISE 5

Date: _____

Circle the correct object in each group.

Circle the third from the right.

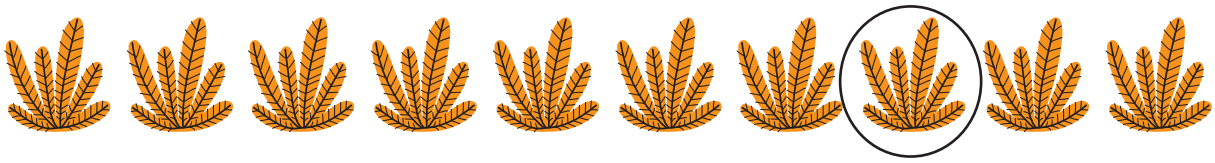

Circle the fifth from the left.

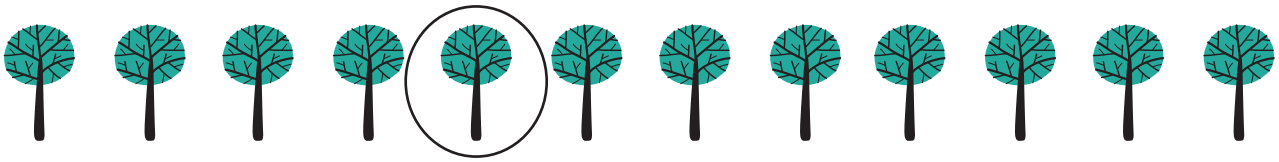

Circle the seventh from the left.

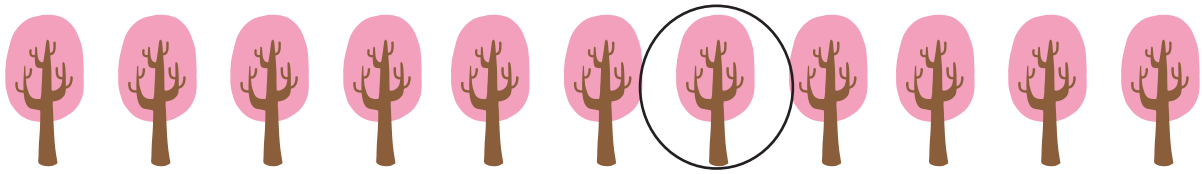

Circle the second from the right.

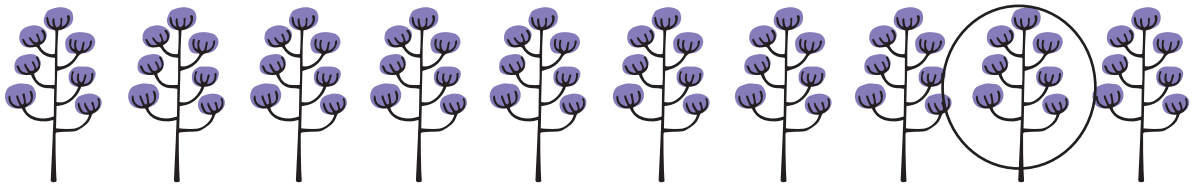

Circle the ninth from the left.

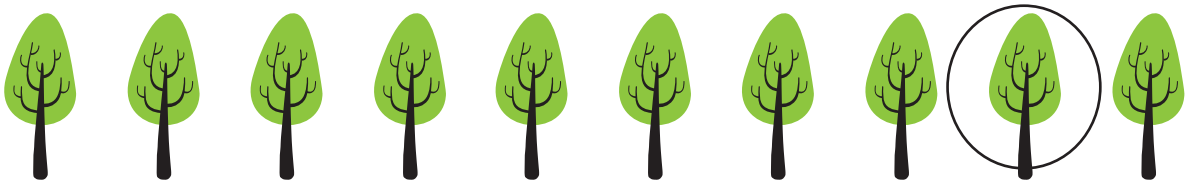

Circle the tenth from the right.

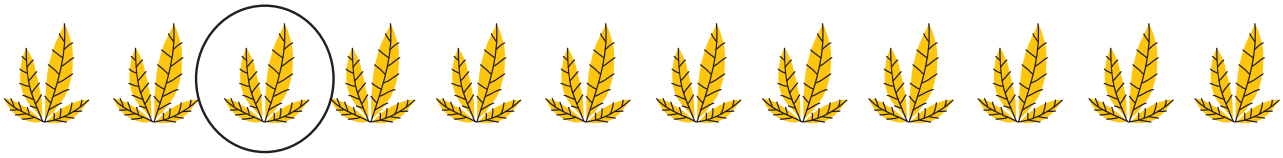

Self-Assessment

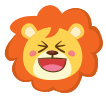

I've got it !

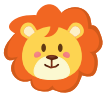

I need more practice.

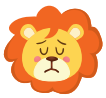

I'm confused.

EXERCISE 6

Date: _____

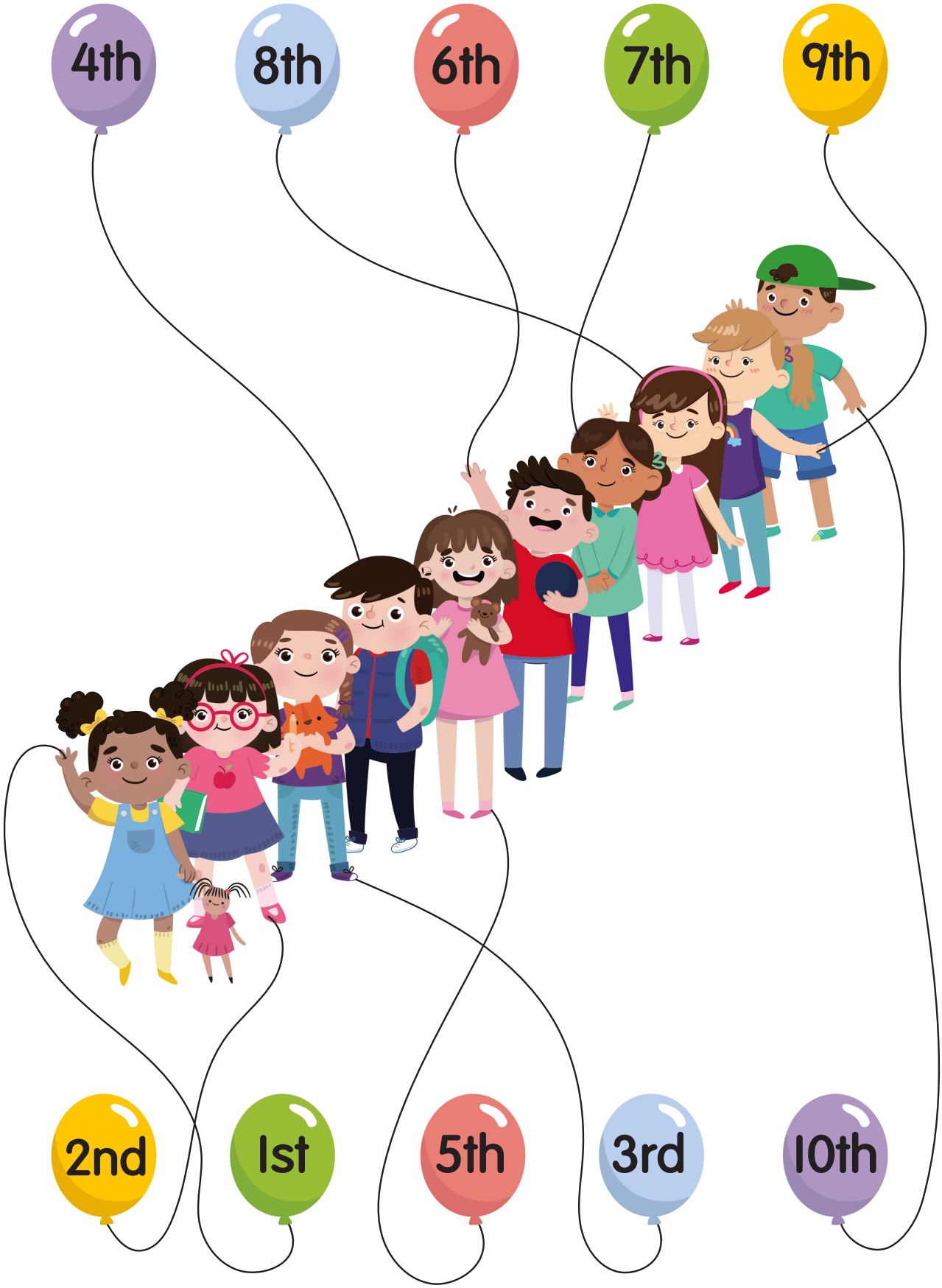

Match correctly.

Self-Assessment

I've got it !

I need more practice.

I'm confused.

EXERCISE 7

Date: _____

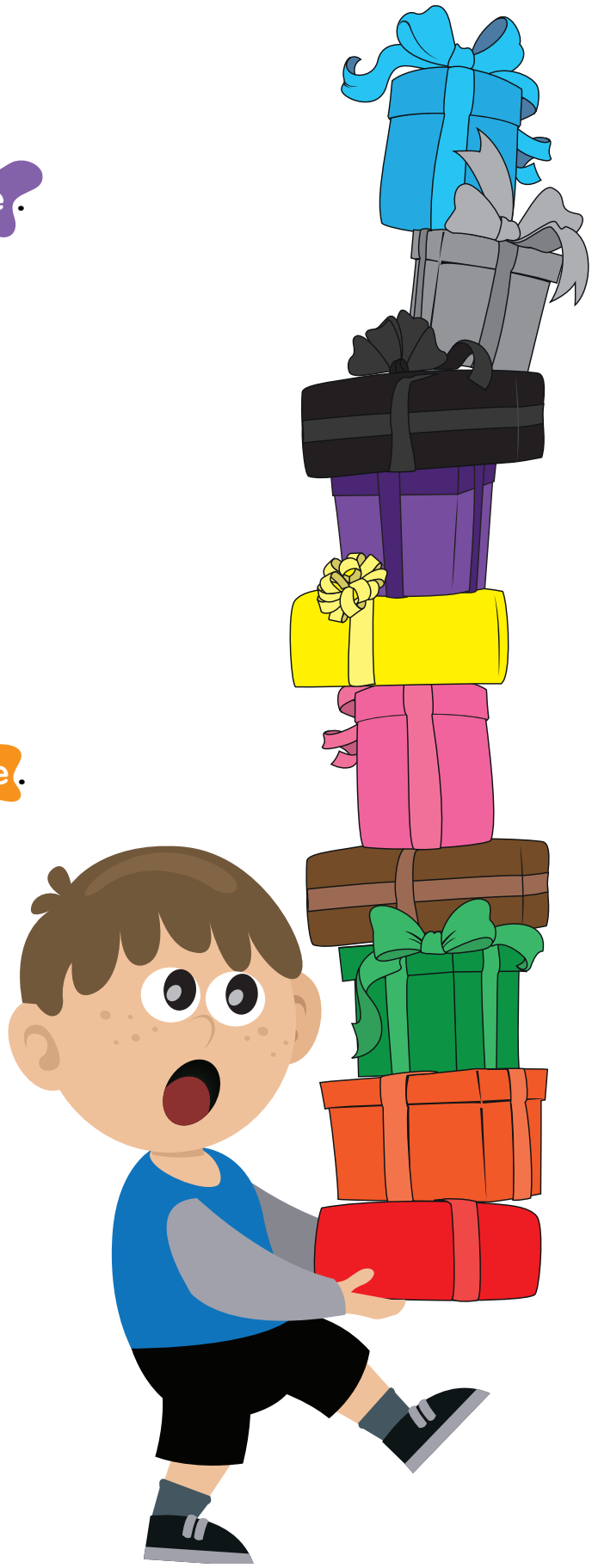

Follow the directions below and colour the gift boxes accordingly.

Start from the bottom,

1. colour the third box green.
2. colour the seventh box purple.
3. colour the fifth box pink.
4. colour the eighth box black.
5. colour the first box red.
6. colour the sixth box yellow.
7. colour the second box orange.
8. colour the forth box brown.
9. colour the ninth box grey.
10. colour the tenth box blue.

Self-Assessment ✓

I've got it !

I need more practice.

I'm confused.

EXERCISE 8

Date: _____

Fill in the blanks with the correct letters. Then, match.

eighth	1st
first	6th
third	10th
sixth	3rd
tenth	8th
ninth	5th
fourth	9th
fifth	2nd
seventh	7th
second	4th

Self-Assessment

I've got it !

I need more practice.

I'm confused.

EXERCISE 9

Date: _____

Write the ordinal numbers in words.

5th fifth

4th fourth

3rd third

10th tenth

7th seventh

6th sixth

8th eighth

2nd second

1st first

9th ninth

Self-Assessment

I've got it !

I need more practice.

I'm confused.

EXERCISE 10

Date: _____

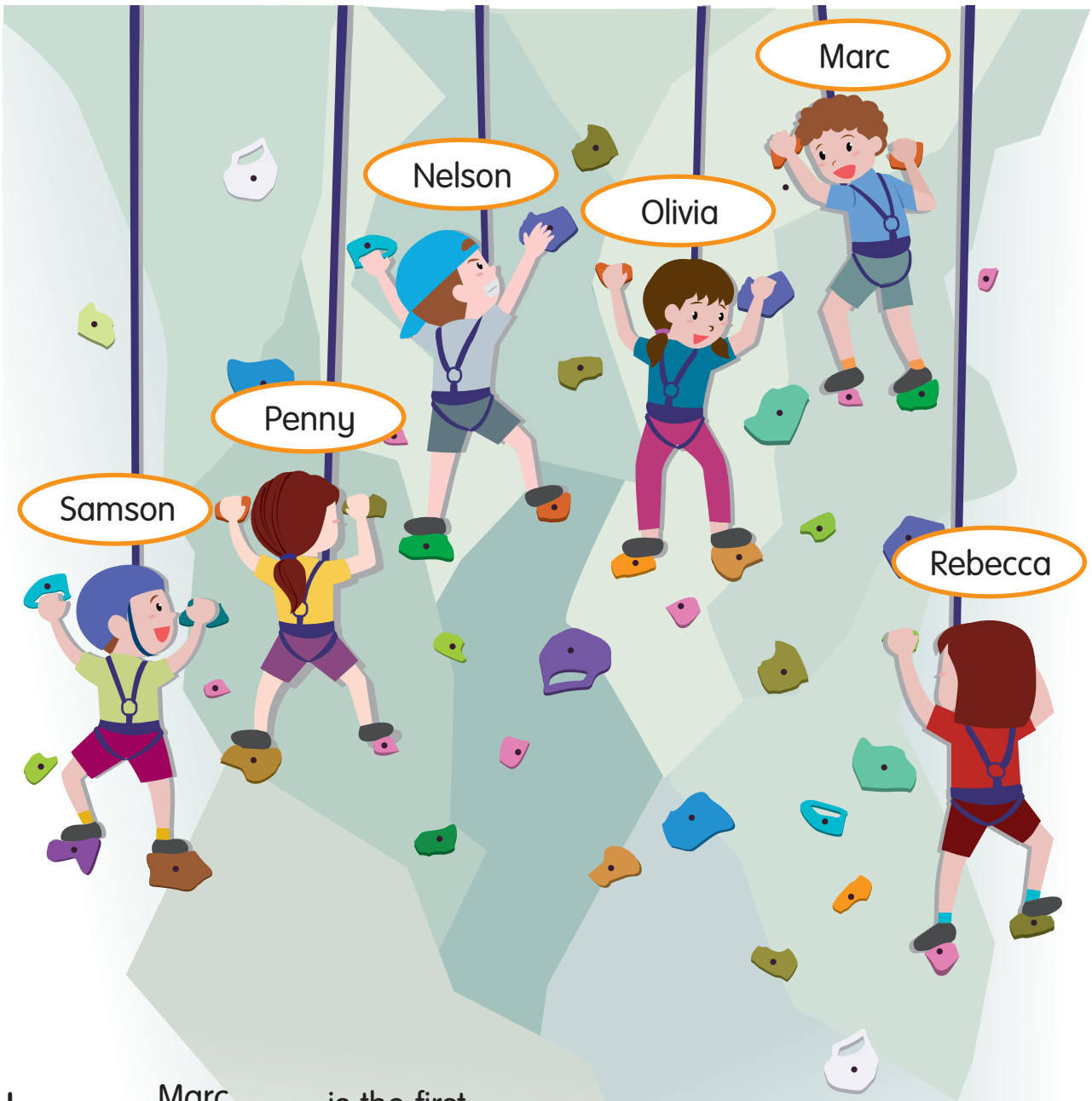

Look at the picture below. Then, fill in the blanks with the correct answers.

Self-Assessment

I've got it !

I need more practice.

I'm confused.

1. ___Marc___ is the first.
2. Who is in the 3rd place? ___Olivia___
3. ___Penny___ is just right after Olivia.
4. ___Rebecca___ is the last.
5. In which position is Penny? ___Fourth___
6. ___Samson___ is right before Rebecca.
7. Samson is in the ___fifth___ place.

Numbers to 20

EXERCISE 1

Date: _____

Count and circle a group of ten. Then, write the answers in numerals and in words.

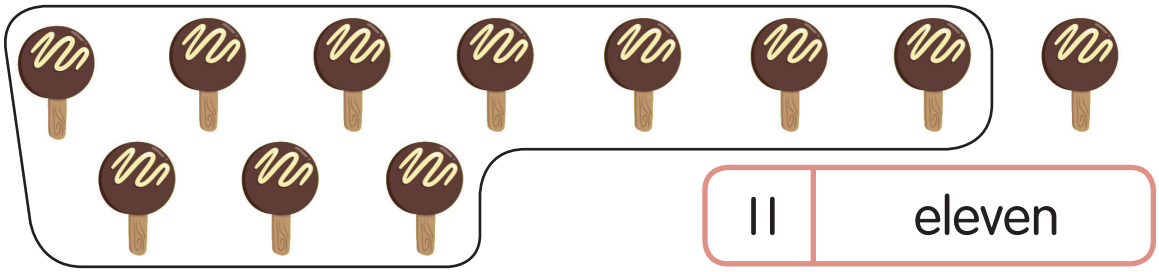

11	eleven

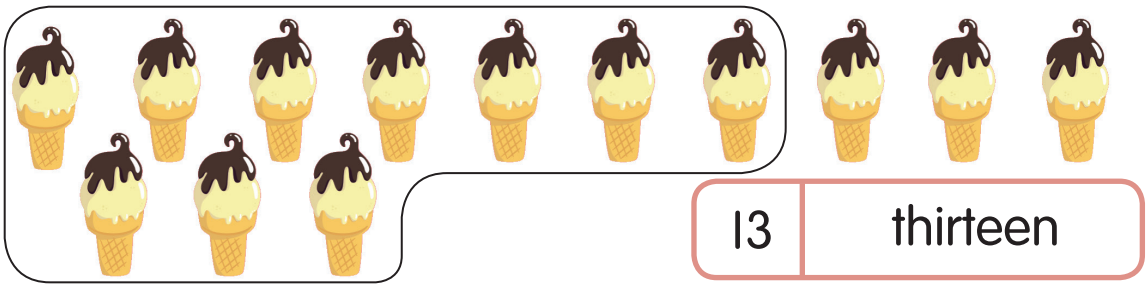

13	thirteen

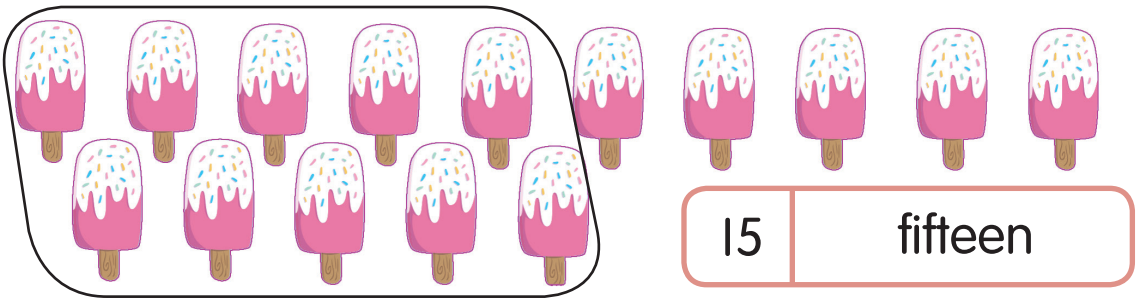

15	fifteen

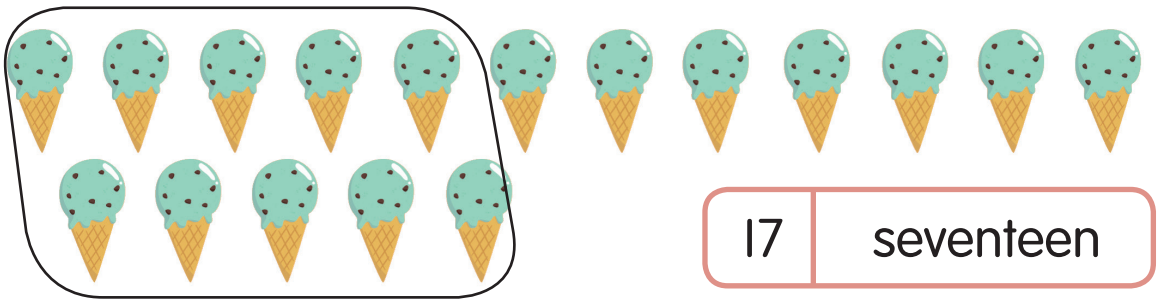

17	seventeen

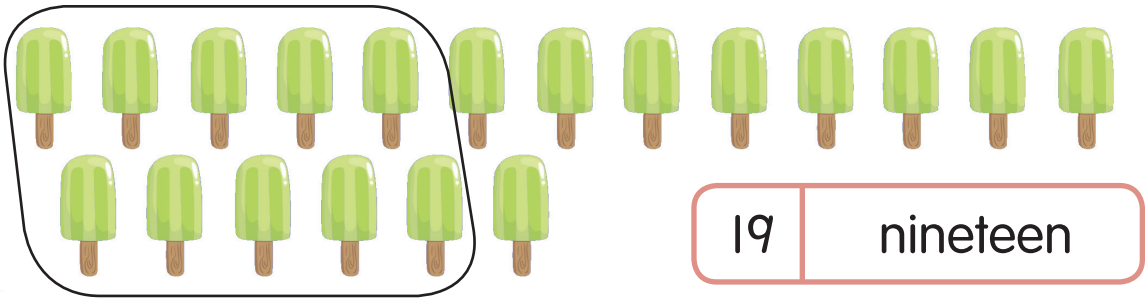

19	nineteen

Self-Assessment ✓

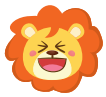

I've got it !

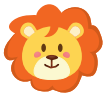

I need more practice.

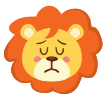

I'm confused.

EXERCISE 2

Date: _____

Count and circle a group of ten. Then, write the answers in numerals and in words.

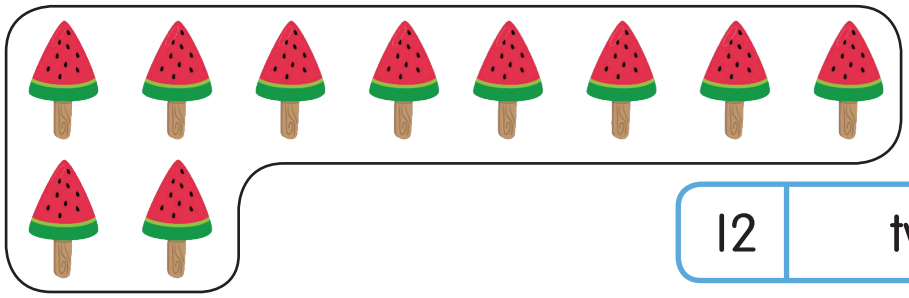

12	twelve

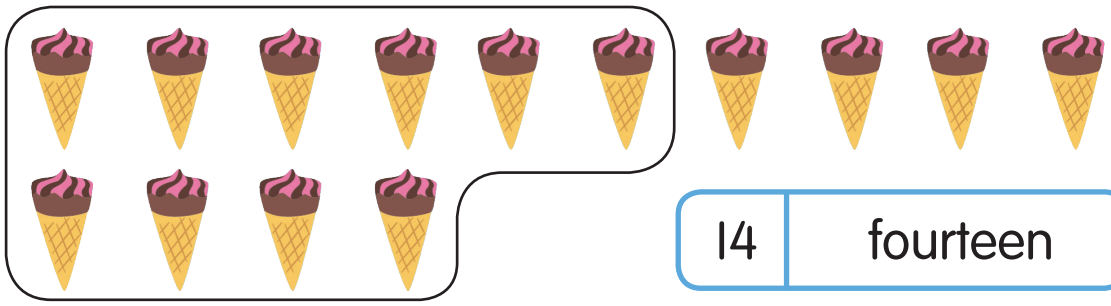

14	fourteen

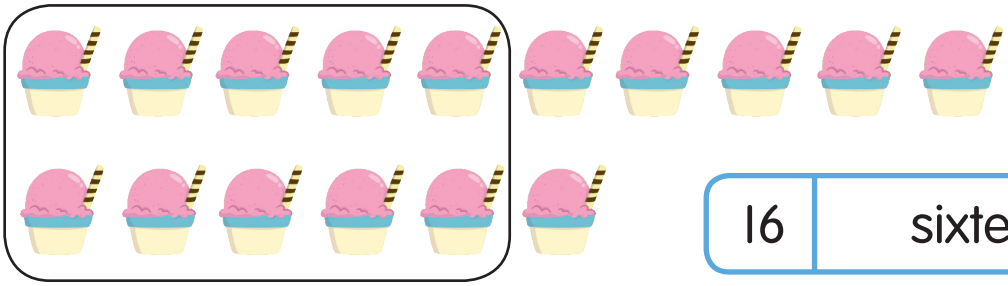

16	sixteen

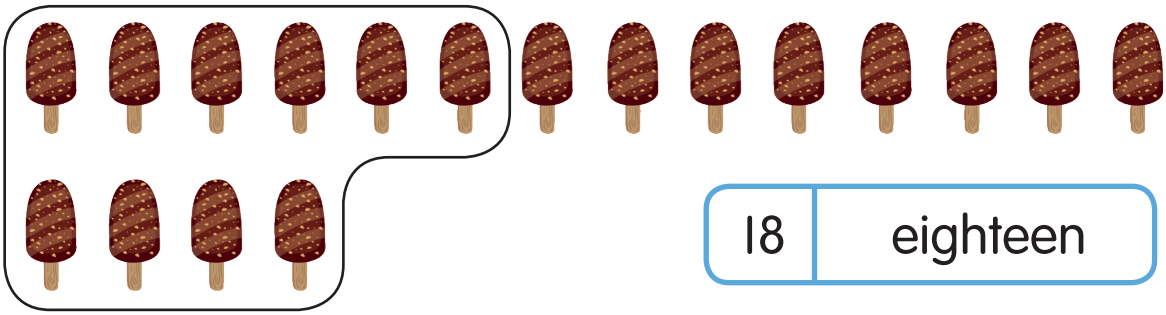

18	eighteen

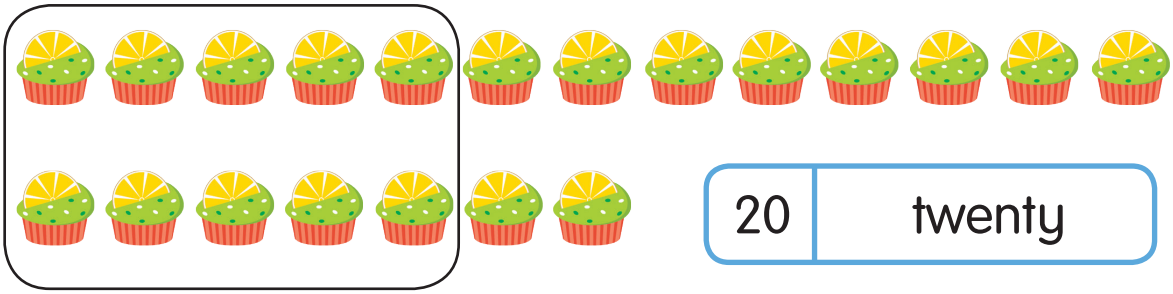

20	twenty

Self-Assessment

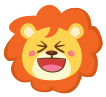

I've got it !

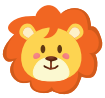

I need more practice.

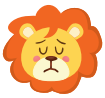

I'm confused.

EXERCISE 3

Date: _____

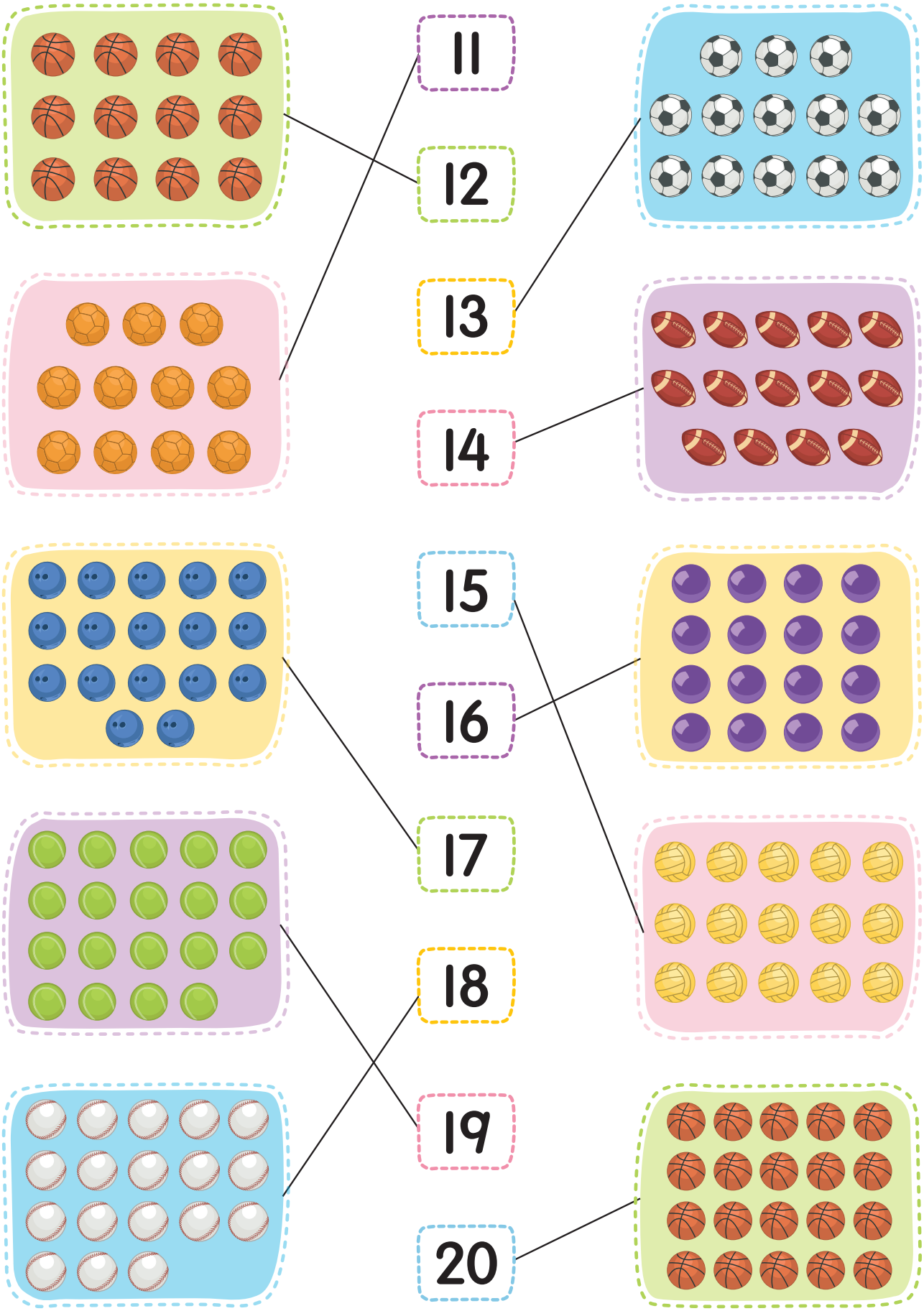

Count and match.

Self-Assessment

I've got it !

I need more practice.

I'm confused.

EXERCISE 4

Date: _____

Count and write the correct answer in each box.

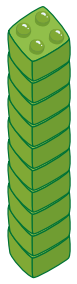

10

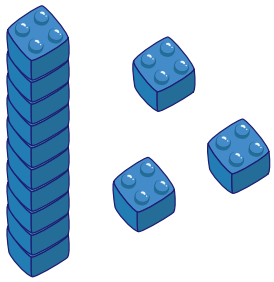

13

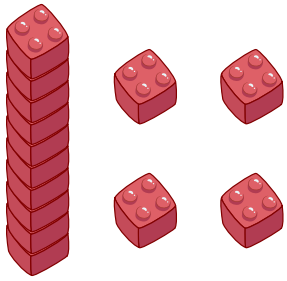

14

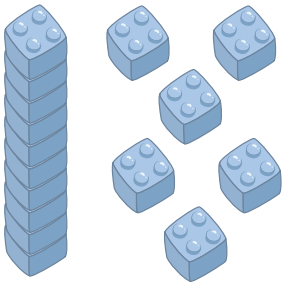

16

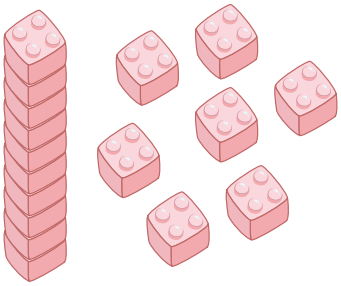

17

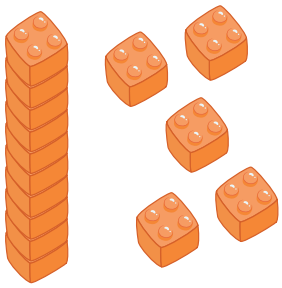

15

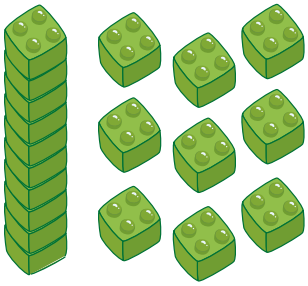

19

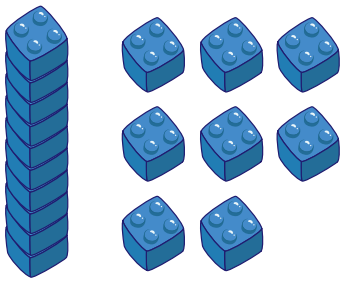

18

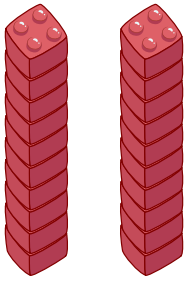

20

Self-Assessment ✓

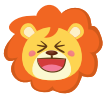

I've got it !

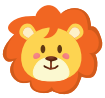

I need more practice.

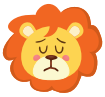

I'm confused.

EXERCISE 5

Date: _____

Look at the picture below carefully. Count and write the correct answers.

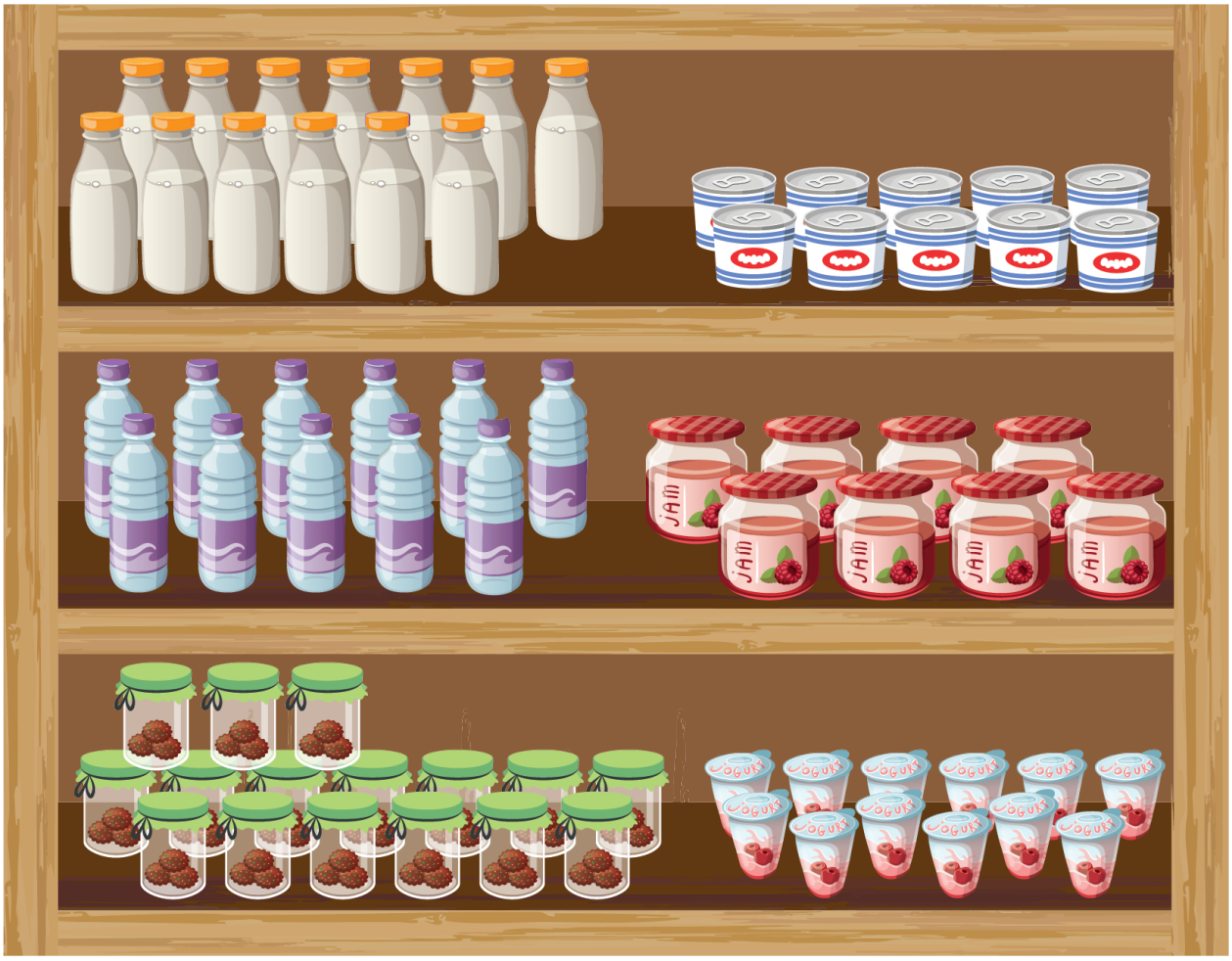

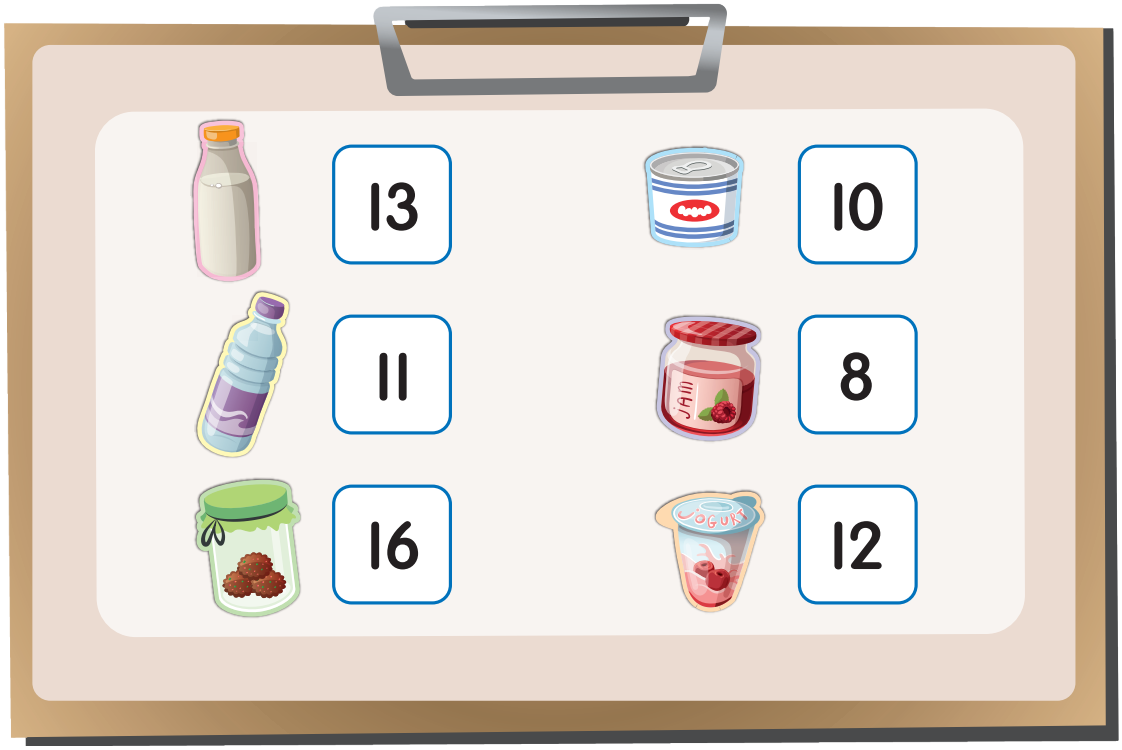

Self-Assessment

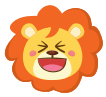

I've got it !

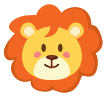

I need more practice.

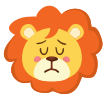

I'm confused.

EXERCISE 6

Date: _____

Circle a group of ten. Then, count and fill in the blanks with the correct answers.

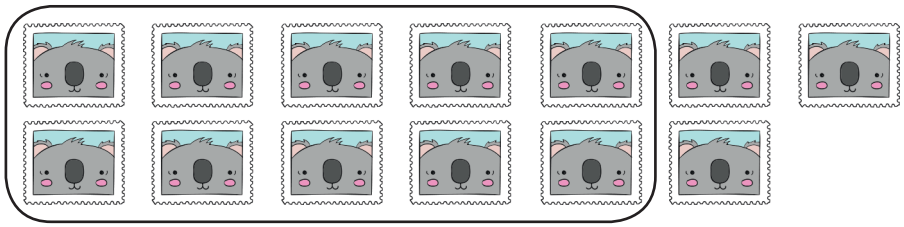

10 and 3 make 13. 10 + 3 = 13

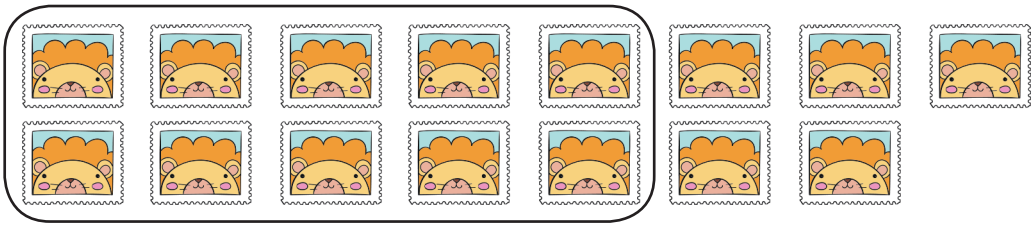

10 and 5 make 15. 10 + 5 = 15

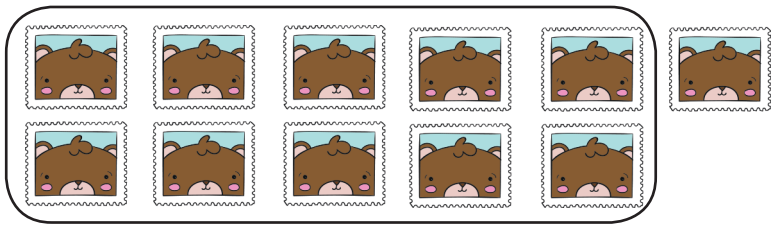

10 and 1 make 11. 10 + 1 = 11

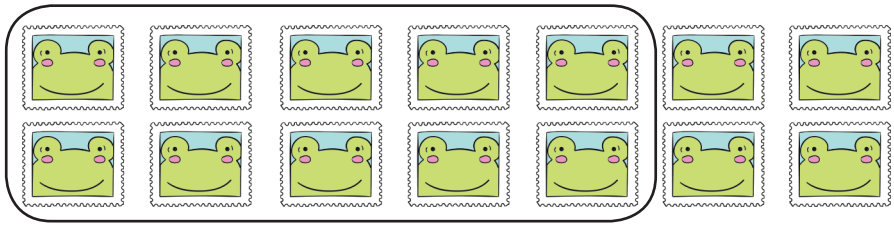

10 and 4 make 14. 10 + 4 = 14

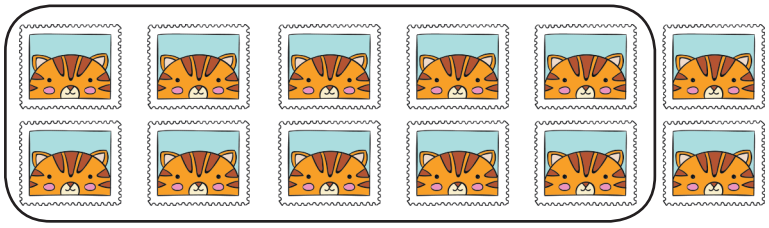

10 and 2 make 12. 10 + 2 = 12

Self-Assessment

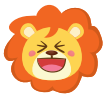

I've got it !

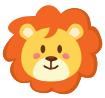

I need more practice.

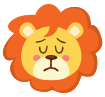

I'm confused.

EXERCISE 7

Date: _____

Circle a group of ten. Then, count and fill in the blanks with the correct answers.

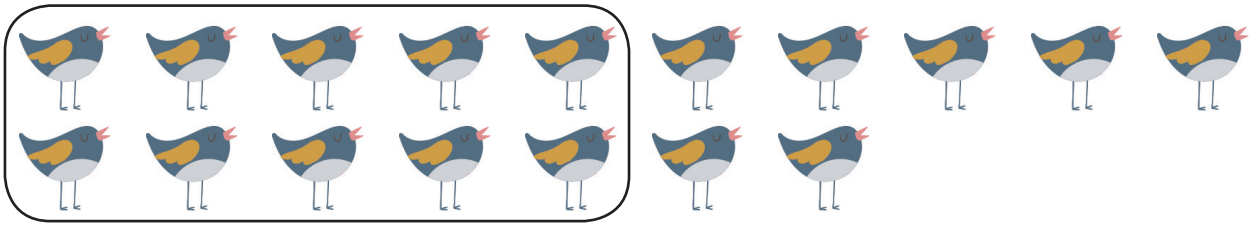

10 and 7 make 17. 10 + 7 = 17

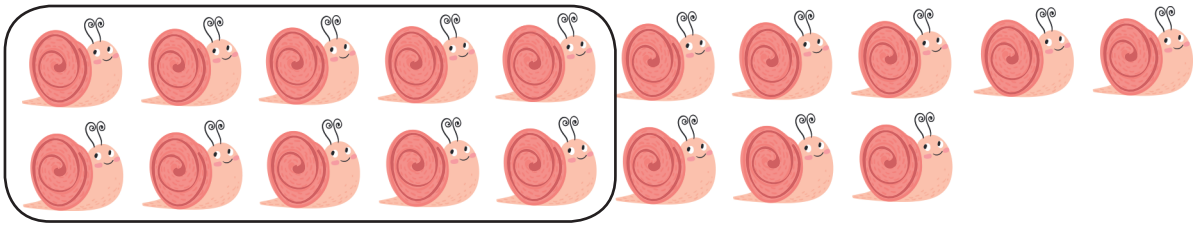

10 and 8 make 18. 10 + 8 = 18

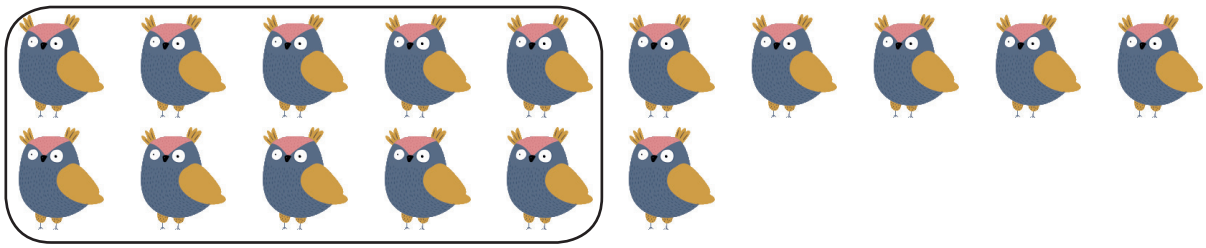

10 and 6 make 16. 10 + 6 = 16

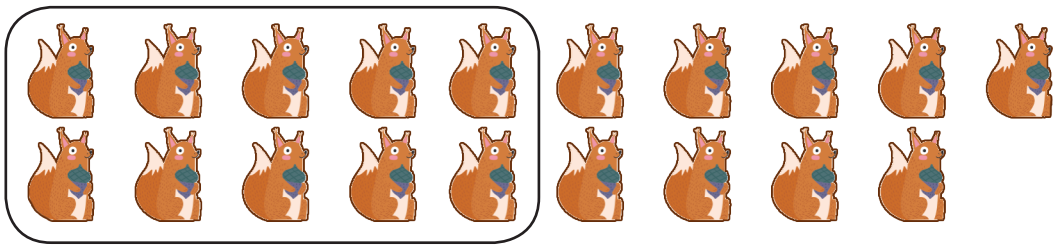

10 and 9 make 19. 10 + 9 = 19

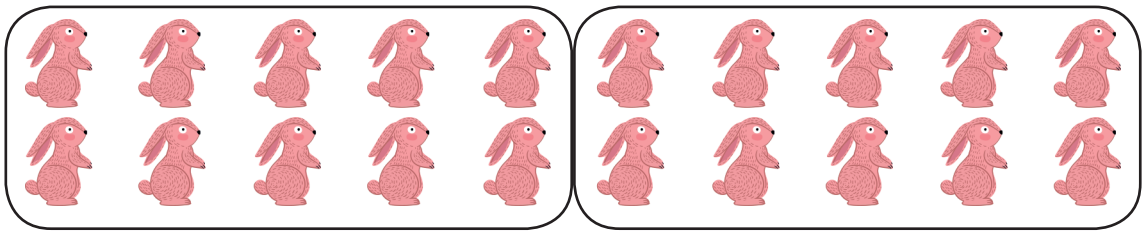

10 and 10 make 20. 10 + 10 = 20

Self-Assessment

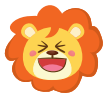

I've got it !

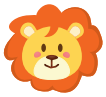

I need more practice.

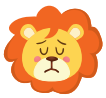

I'm confused.

EXERCISE 8

Date: _____

Fill in the missing numbers and number words.

1	2	3	4	5
one	two	three	four	five

6	7	8	9	10
six	seven	eight	nine	ten

11	12	13	14	15
eleven	twelve	thirteen	fourteen	fifteen

16	17	18	19	20
sixteen	seventeen	eighteen	nineteen	twenty

Self-Assessment ✓

I've got it !

I need more practice.

I'm confused.

EXERCISE 9

Date: _____

Arrange the numbers in the correct order. Start with the smallest number.

14	12	13	16	15
12	9	11	10	13
18	19	15	17	16
17	15	18	14	16

12	13	14	15	16
9	10	11	12	13
15	16	17	18	19
14	15	16	17	18

Arrange the numbers in the correct order. Start with the greatest number.

12	15	14	13	16
13	11	14	12	10
17	14	18	15	16
19	17	16	18	20

16	15	14	13	12
14	13	12	11	10
18	17	16	15	14
20	19	18	17	16

Self-Assessment ✓

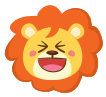

I've got it !

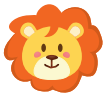

I need more practice.

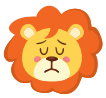

I'm confused.

EXERCISE 10

Date: _____

Fill in the blanks to complete the number patterns.

3 6 9 12 15 18

7 9 11 13 15 17

4 5 6 7 8 9

6 8 10 12 14 16

7 9 11 13 15 17

15 13 11 9 7 5

20 18 16 14 12 10

5 8 11 14 17 20

Self-Assessment

I've got it !

I need more practice.

I'm confused.

EXERCISE 11

Date: _____

Fill in the missing numbers.

8	9	10	11	12	13
15	14	13	12	11	10
10	11	12	13	14	15
14	15	16	17	18	19
15	16	17	18	19	20
19	18	17	16	15	14
12	13	14	15	16	17
14	13	12	11	10	9

Self-Assessment ✓

I've got it !

I need more practice.

I'm confused.

Addition within 20

EXERCISE 1

Date: _____

Use the number line below to add by counting on.

0 1 2 3 4 5 6 7 8 9 10 11 12 13 14 15 16 17 18 19 20

9 + 9 = 18	2 + 9 = 11
7 + 8 = 15	6 + 3 = 9
5 + 6 = 11	9 + 4 = 13
9 + 10 = 19	8 + 9 = 17
6 + 6 = 12	7 + 7 = 14
8 + 8 = 16	6 + 9 = 15
7 + 6 = 13	7 + 5 = 12
3 + 8 = 11	5 + 9 = 14

Self-Assessment ✓

I've got it !

I need more practice.

I'm confused.

EXERCISE 2

Date: _____

Use the number line below to add by counting on.

0 1 2 3 4 5 6 7 8 9 10 11 12 13 14 15 16 17 18 19 20

3 + 9 = 12	8 + 12 = 20
5 + 10 = 15	12 + 2 = 14
6 + 7 = 13	4 + 11 = 15
15 + 3 = 18	16 + 4 = 20
6 + 13 = 19	9 + 9 = 18
5 + 12 = 17	15 + 4 = 19
9 + 7 = 16	8 + 6 = 14
13 + 4 = 17	10 + 3 = 13

Self-Assessment ✓

I've got it !

I need more practice.

I'm confused.

EXERCISE 3

Date: _____

Fill in the blanks with the correct answers.

6 + 2 = 8	0 + 13 = 13
2 + 7 = 9	14 + 5 = 19
9 + 8 = 17	4 + 12 = 16
7 + 12 = 19	10 + 5 = 15
13 + 5 = 18	14 + 3 = 17
11 + 2 = 13	10 + 10 = 20
7 + 8 = 15	3 + 17 = 20

Self-Assessment ✓

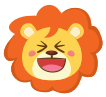

I've got it !

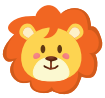

I need more practice.

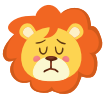

I'm confused.

EXERCISE 4

Date: _____

Add.

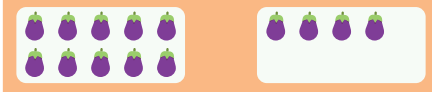

10 + 4 = 14

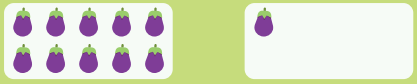

10 + 1 = 11

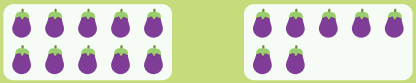

10 + 7 = 17

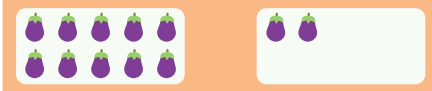

10 + 2 = 12

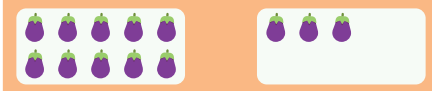

10 + 3 = 13

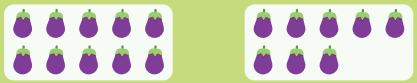

10 + 8 = 18

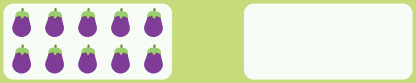

10 + 0 = 10

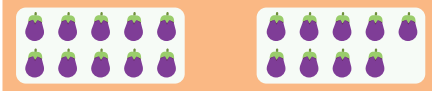

10 + 9 = 19

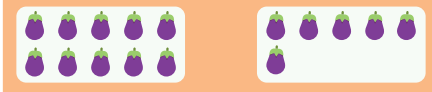

10 + 6 = 16

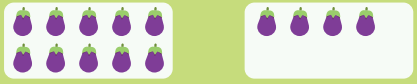

10 + 4 = 14

Self-Assessment ✓

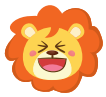

I've got it !

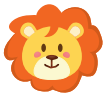

I need more practice.

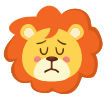

I'm confused.

EXERCISE 5

Date: _____

Add.

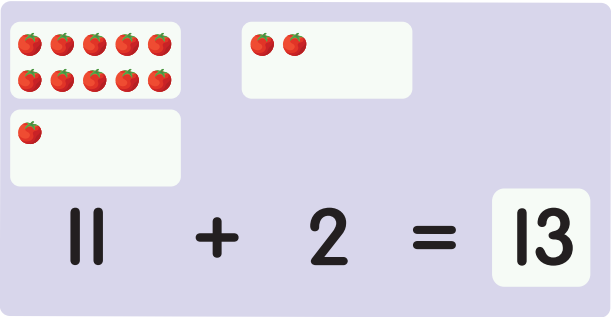

11 + 2 = 13

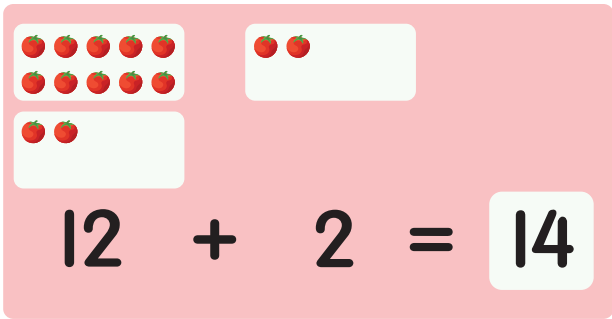

12 + 2 = 14

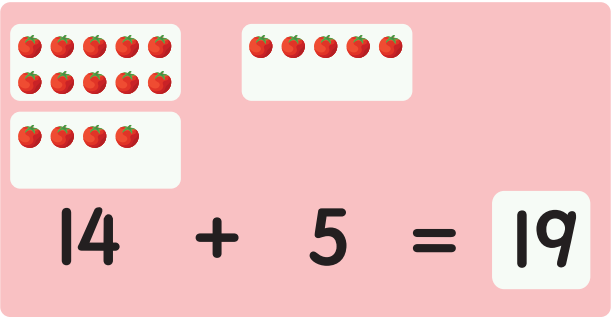

14 + 5 = 19

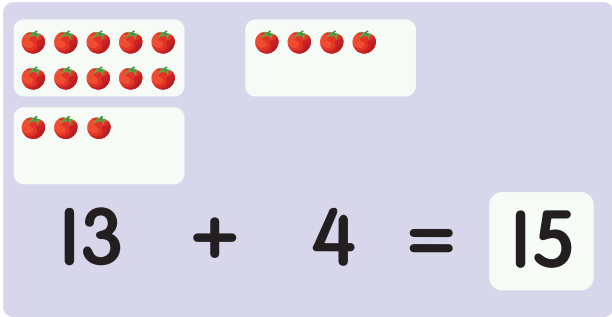

13 + 4 = 15

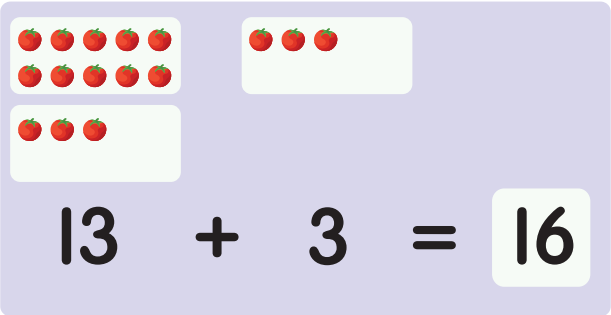

13 + 3 = 16

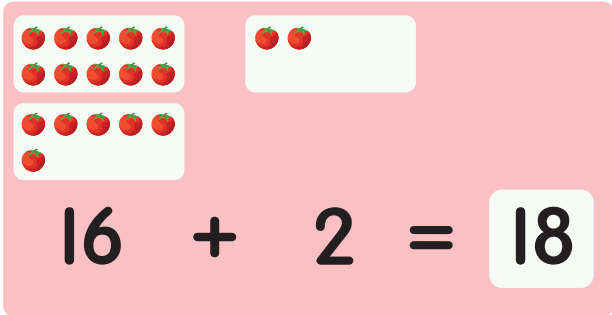

16 + 2 = 18

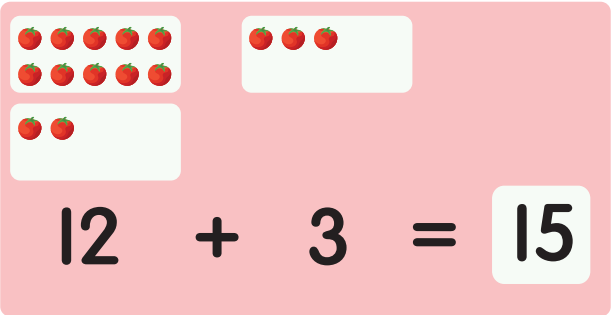

12 + 3 = 15

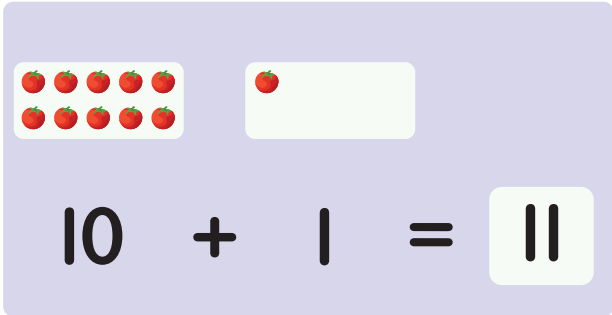

10 + 1 = 11

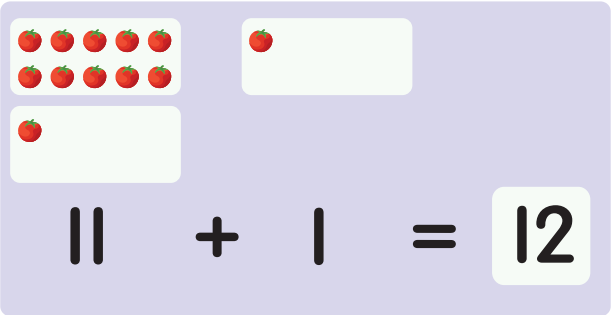

11 + 1 = 12

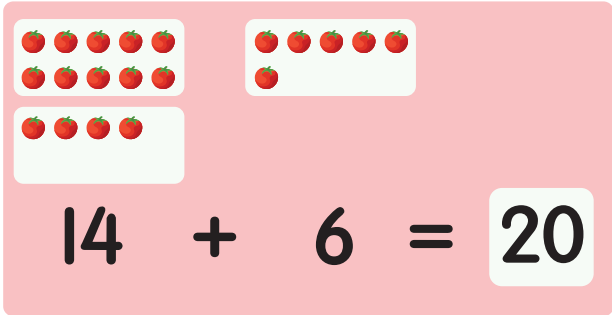

14 + 6 = 20

Self-Assessment ✓

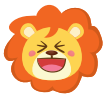

I've got it !

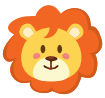

I need more practice.

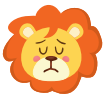

I'm confused.

EXERCISE 6

Date: _____

Circle a group of ten. Then, add and fill in the blanks with the correct answers.

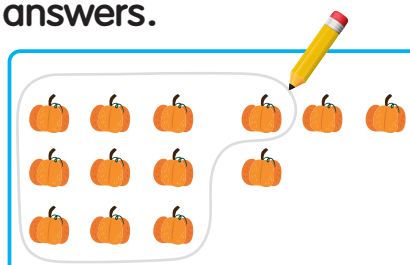

9 + 4 = 13

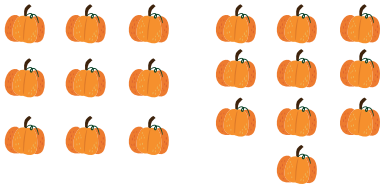

9 + 10 = 19

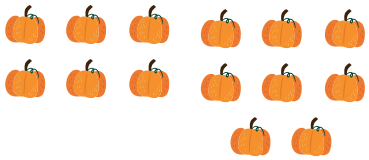

6 + 8 = 14

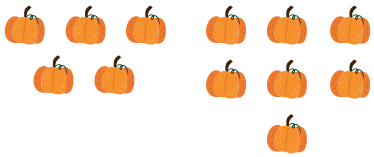

5 + 7 = 12

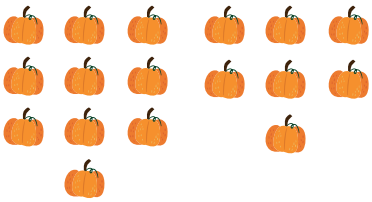

10 + 7 = 17

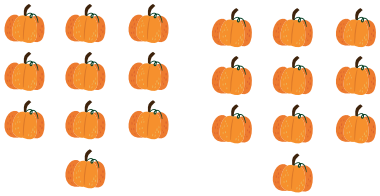

10 + 10 = 20

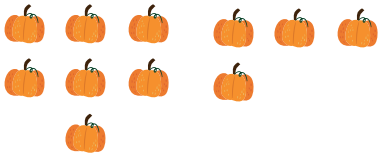

7 + 4 = 11

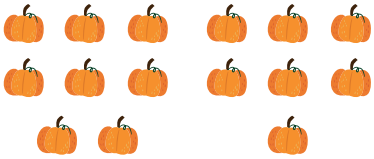

8 + 7 = 15

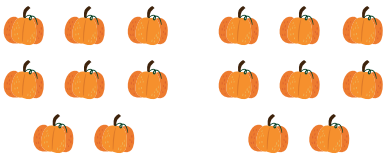

8 + 8 = 16

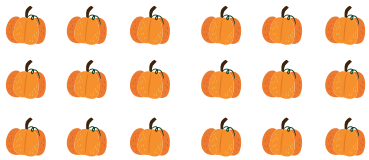

9 + 9 = 18

Self-Assessment

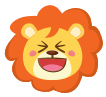

I've got it !

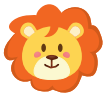

I need more practice.

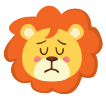

I'm confused.

EXERCISE 7

Date: _____

Regroup the numbers to make ten. Then, add.

8 + 4 = 12
2 2

7 + 4 = 11
3 1

9 + 6 = 15
1 5

7 + 9 = 16
6 1

5 + 8 = 13
3 2

8 + 9 = 17
7 1

3 + 9 = 12
2 1

7 + 7 = 14
3 4

6 + 5 = 14
4 1

9 + 9 = 18
8 1

Self-Assessment ✓

I've got it !

I need more practice.

I'm confused.

EXERCISE 8

Date: _____

Regroup and add.

12 + 5 = 17 10 2	14 + 2 = 16 10 4
13 + 2 = 15 10 3	14 + 4 = 18 10 4
11 + 9 = 20 10 1	12 + 7 = 19 10 2
12 + 2 = 14 10 2	11 + 2 = 13 10 1
13 + 6 = 19 10 3	17 + 3 = 20 10 7

Self-Assessment ✓

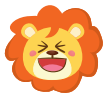
I've got it !

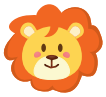
I need more practice.

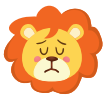
I'm confused.

EXERCISE 9

Date: _____

Add.

1	0	
+	4	
1	4	

1	1	
+	2	
1	3	

1	2	
+	3	
1	5	

1	5	
+	4	
1	9	

1	4	
+	2	
1	6	

1	6	
+	2	
1	8	

1	2	
+	5	
1	7	

1	0	
+ 1	0	
2	0	

Self-Assessment

I've got it !

I need more practice.

I'm confused.

EXERCISE 10

Date: _____

Add.

1	1	
+	3	
1	4	

	4	
+ 1	4	
1	8	

1	2	
+	3	
1	5	

	3	
+ 1	3	
1	6	

	8	
+ 1	0	
1	8	

1	3	
+	6	
1	9	

	2	
+ 1	5	
1	7	

1	2	
+	8	
2	0	

Self-Assessment ✓

I've got it !

I need more practice.

I'm confused.

EXERCISE 11

Date: _____

Fill in each blank with the correct number to make 10.

6 + 4 = 10

8 + 2 = 10

3 + 7 = 10

0 + 10 = 10

1 + 9 = 10

4 + 6 = 10

2 + 8 = 10

7 + 3 = 10

10 + 0 = 10

9 + 1 = 10

Self-Assessment

I've got it !

I need more practice.

I'm confused.

Write additions that total up to 10.

1 + 9 = 10

4 + 6 = 10

2 + 8 = 10

5 + 5 = 10

3 + 7 = 10

10 + 0 = 10

EXERCISE 12

Date: _____

Fill in each blank with the correct number to make 20.

3 + 17 = 20

7 + 13 = 20

9 + 11 = 20

1 + 19 = 20

2 + 18 = 20

8 + 12 = 20

10 + 10 = 20

6 + 14 = 20

4 + 16 = 20

5 + 15 = 20

Self-Assessment ✓

I've got it !

I need more practice.

I'm confused.

Write additions that total up to 20.

1 + 19 = 20

6 + 14 = 20

2 + 18 = 20

7 + 13 = 20

3 + 17 = 20

8 + 12 = 20

4 + 16 = 20

9 + 11 = 20

5 + 15 = 20

10 + 10 = 20

Subtraction within 20

EXERCISE 1

Date: _____

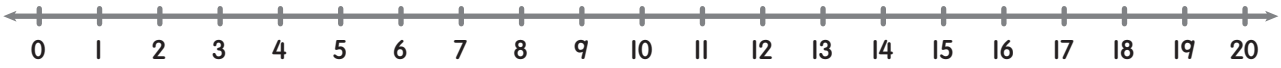

Use the number line below to subtract by counting back.

11 − 2 = 9	12 − 6 = 6
15 − 10 = 5	17 − 15 = 2
13 − 4 = 9	15 − 8 = 7
19 − 8 = 11	16 − 9 = 7
11 − 5 = 6	17 − 8 = 9
20 − 10 = 10	18 − 6 = 12
18 − 9 = 9	15 − 2 = 13
20 − 12 = 8	14 − 10 = 4

Self-Assessment ✓

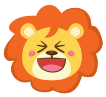
I've got it !

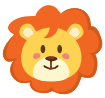
I need more practice.

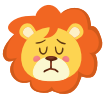
I'm confused.

EXERCISE 2

Date: _____

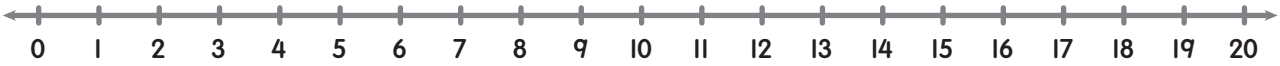

Use the number line below to subtract by counting back.

13 − 7 = 6	15 − 6 = 9
12 − 8 = 4	18 − 4 = 14
17 − 4 = 13	14 − 5 = 9
16 − 8 = 8	16 − 6 = 10
14 − 7 = 7	20 − 3 = 17
19 − 2 = 17	15 − 8 = 7
10 − 7 = 3	12 − 9 = 3
13 − 9 = 4	18 − 5 = 13

Self-Assessment ✓

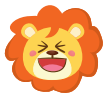

I've got it !

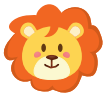

I need more practice.

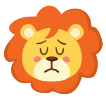

I'm confused.

EXERCISE 3

Date: _____

Use the number line to count back and subtract. Then, write the correct answer in the box.

16 –

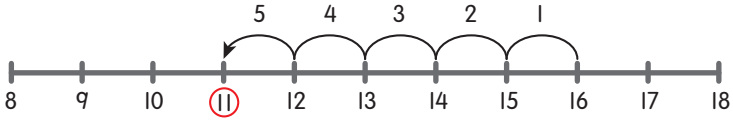

5 = 11

18 – 9 = 9

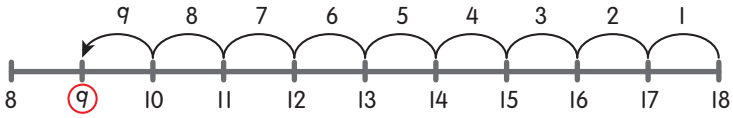

13 – 5 = 8

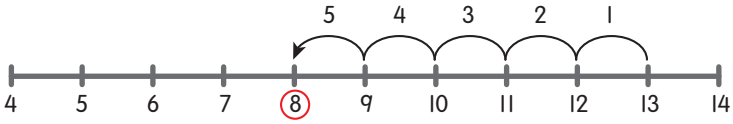

12 – 7 = 5

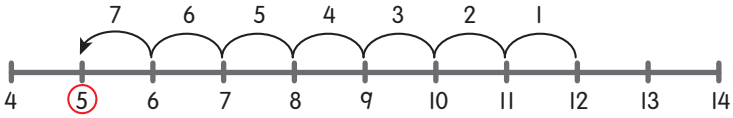

14 – 8 = 6

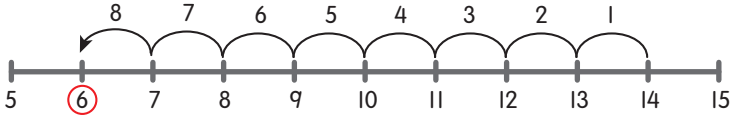

17 –

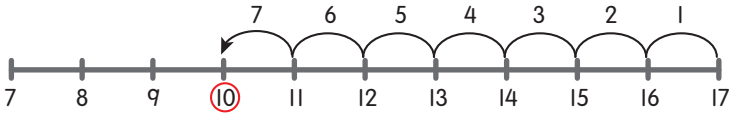

7 = 10

13 – 6 = 7

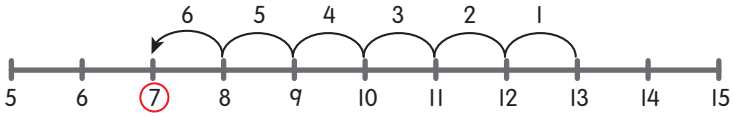

16 – 8 = 8

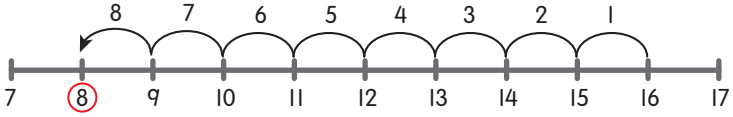

Self-Assessment

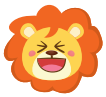

I've got it !

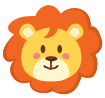

I need more practice.

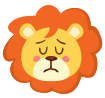

I'm confused.

EXERCISE 4

Date: _____

Fill in the blanks with the correct answers.

6 − 3 = 3	11 − 1 = 10
9 − 2 = 7	16 − 5 = 11
9 − 5 = 4	17 − 14 = 3
7 − 6 = 1	14 − 4 = 10
16 − 4 = 12	15 − 7 = 8
14 − 2 = 12	20 − 10 = 10
15 − 10 = 5	19 − 6 = 13
18 − 9 = 9	20 − 0 = 20

Self-Assessment ✓

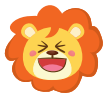

I've got it !

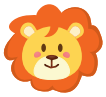

I need more practice.

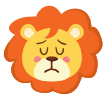

I'm confused.

EXERCISE 5

Date: _____

Subtract.

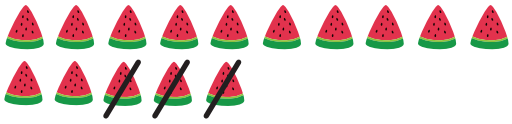

15 − 3 = 12

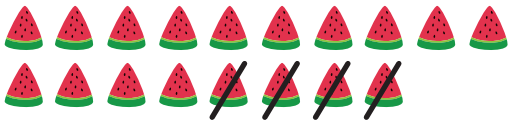

18 − 4 = 14

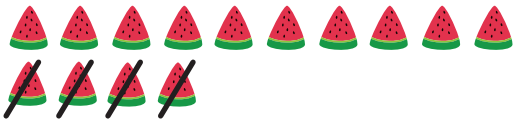

14 − 4 = 10

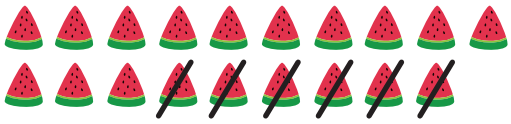

19 − 6 = 13

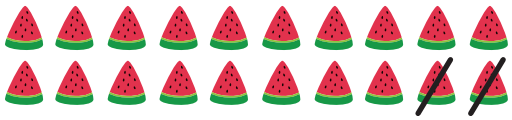

20 − 2 = 18

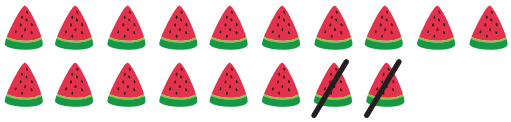

18 − 2 = 16

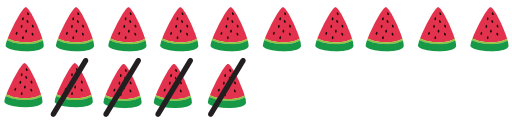

15 − 4 = 11

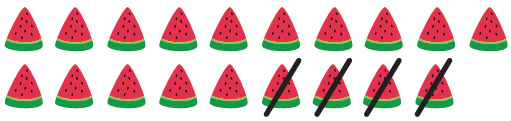

19 − 4 = 15

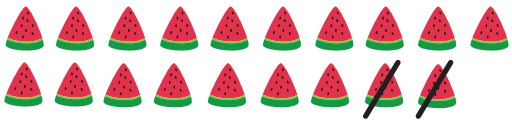

19 − 2 = 17

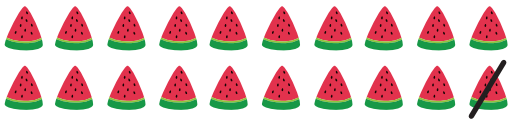

20 − 1 = 19

Self-Assessment ✓

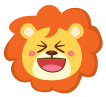

I've got it !

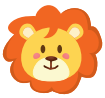

I need more practice.

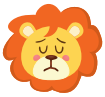

I'm confused.

EXERCISE 6

Date: _____

Regroup the numbers into tens and ones. Then, subtract.

14 − 3
= 10 4 − 3
= 10 + 1
= 11

16 − 4
= 10 6 − 4
= 10 + 2
= 12

18 − 2
= 10 8 − 2
= 10 + 6
= 16

19 − 5
= 10 9 − 5
= 10 + 4
= 14

15 − 3
= 10 5 − 3
= 10 + 2
= 12

12 − 2
= 10 2 − 2
= 10 + 0
= 10

17 − 4
= 10 7 − 4
= 10 + 3
= 13

16 − 3
= 10 6 − 3
= 10 + 3
= 13

Self-Assessment

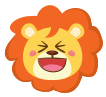
I've got it !

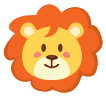
I need more practice.

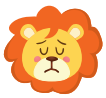
I'm confused.

EXERCISE 7

Date: _____

Subtract.

13 − 2 = 11	19 − 1 = 18
16 − 4 = 12	19 − 4 = 15
17 − 3 = 14	16 − 2 = 14
19 − 6 = 13	18 − 6 = 12
18 − 3 = 15	12 − 1 = 11
14 − 4 = 10	18 − 5 = 13
19 − 2 = 17	13 − 3 = 10
18 − 2 = 16	19 − 3 = 16

Self-Assessment ✓

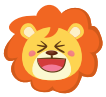

I've got it !

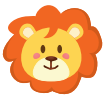

I need more practice.

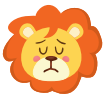

I'm confused.

EXERCISE 8

Date: _____

Regroup the numbers into tens and ones. Then, subtract.

12 − 6
= 2 10 − 6
= 2 + 4
= 6

17 − 8
= 7 10 − 8
= 7 + 2
= 9

13 − 8
= 3 10 − 8
= 3 + 2
= 5

13 − 6
= 3 10 − 6
= 3 + 4
= 7

12 − 9
= 2 10 − 9
= 2 + 1
= 3

11 − 7
= 1 10 − 7
= 1 + 3
= 4

18 − 9
= 8 10 − 9
= 8 + 1
= 9

16 − 8
= 6 10 − 8
= 6 + 2
= 8

Self-Assessment ✓

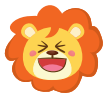
I've got it !

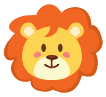
I need more practice.

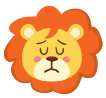
I'm confused.

EXERCISE 9

Date: _____

Subtract.

12 − 8 = 4	16 − 7 = 9
14 − 9 = 5	14 − 7 = 7
12 − 5 = 7	13 − 8 = 5
11 − 9 = 2	14 − 8 = 6
17 − 8 = 9	13 − 6 = 7
12 − 4 = 8	11 − 8 = 3
11 − 7 = 4	15 − 9 = 6
15 − 6 = 9	18 − 9 = 9

Self-Assessment

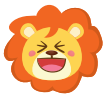

I've got it !

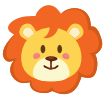

I need more practice.

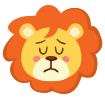

I'm confused.

EXERCISE 10

Date: _____

Subtract.

	1	3
−		2
	1	1

	1	5
−		3
	1	2

	1	5
−		5
	1	0

	1	7
−		3
	1	4

	1	9
−		2
	1	7

	1	8
−		2
	1	6

	1	6
−		3
	1	3

	1	7
−		2
	1	5

Self-Assessment ✓

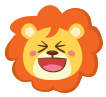

I've got it !

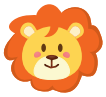

I need more practice.

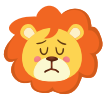

I'm confused.

EXERCISE 11

Date: _____

Subtract.

1	7	
−	5	
1	2	

1	8	
−	7	
1	1	

1	6	
−	6	
1	0	

1	6	
−	2	
1	4	

1	7	
−	4	
1	3	

1	8	
−	3	
1	5	

1	9	
−	1	
1	8	

1	3	
−	2	
1	1	

Self-Assessment ✓

I've got it !

I need more practice.

I'm confused.

EXERCISE 1

Date: _____

Compare each group of objects below. Circle the longer object.

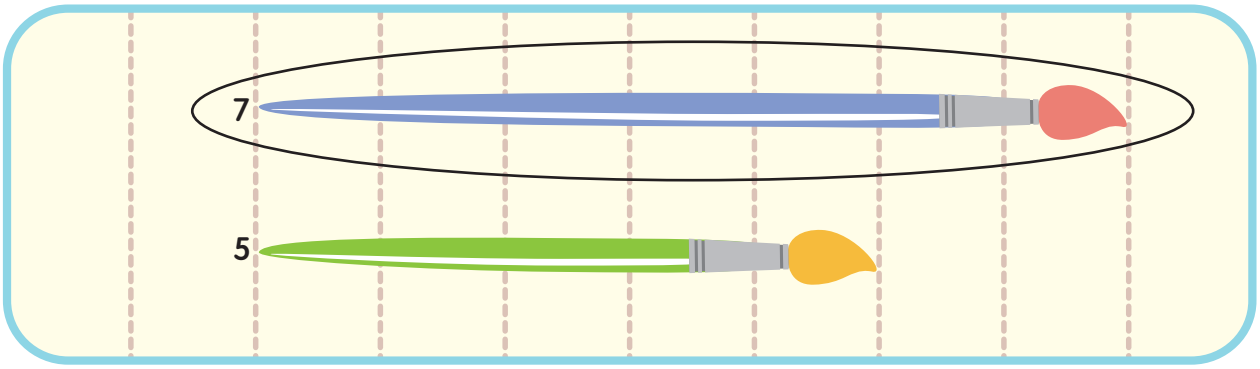

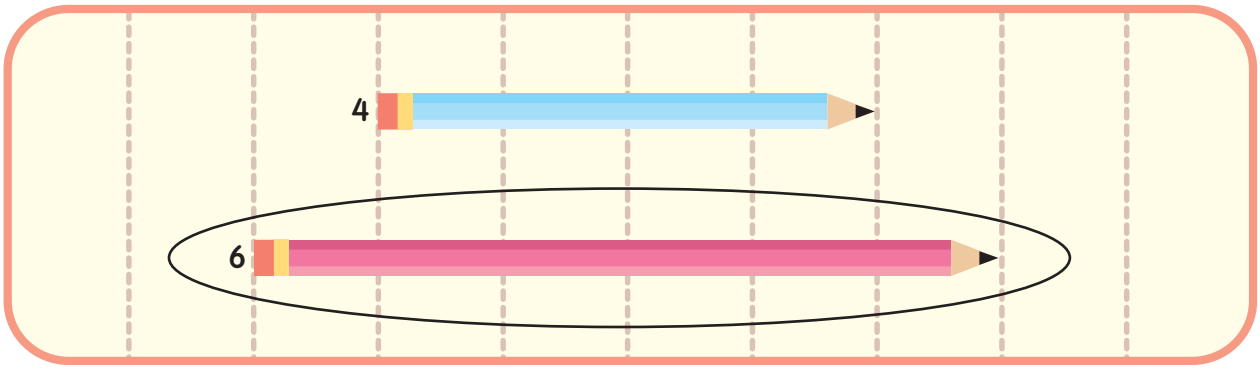

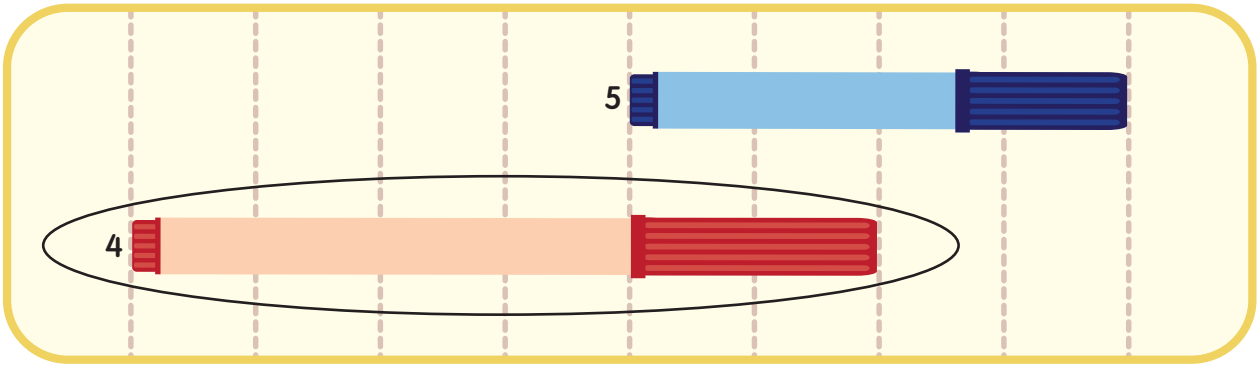

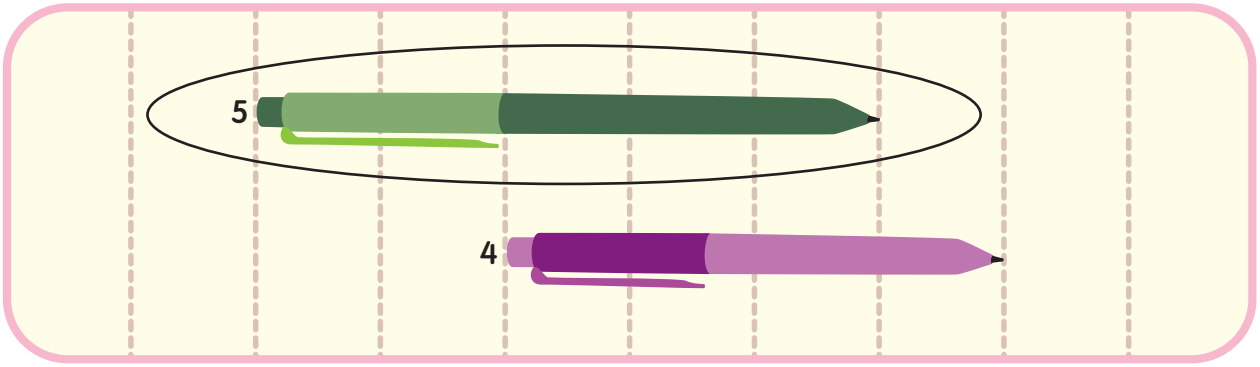

Self-Assessment

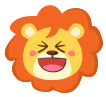

I've got it !

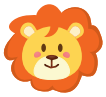

I need more practice.

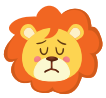

I'm confused.

EXERCISE 2

Date: _____

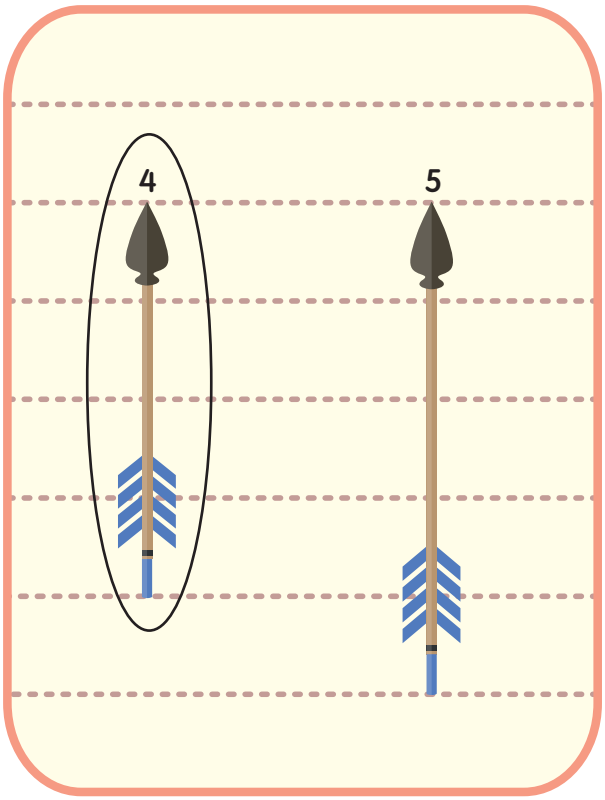

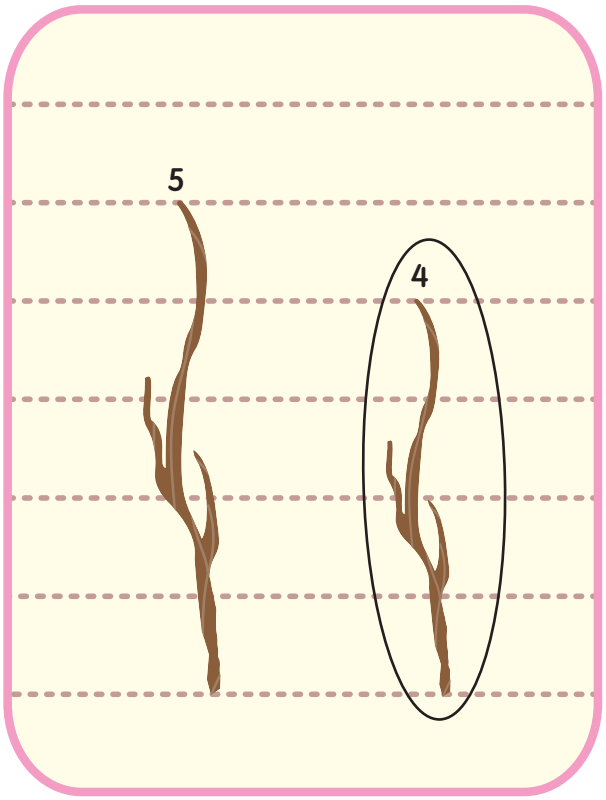

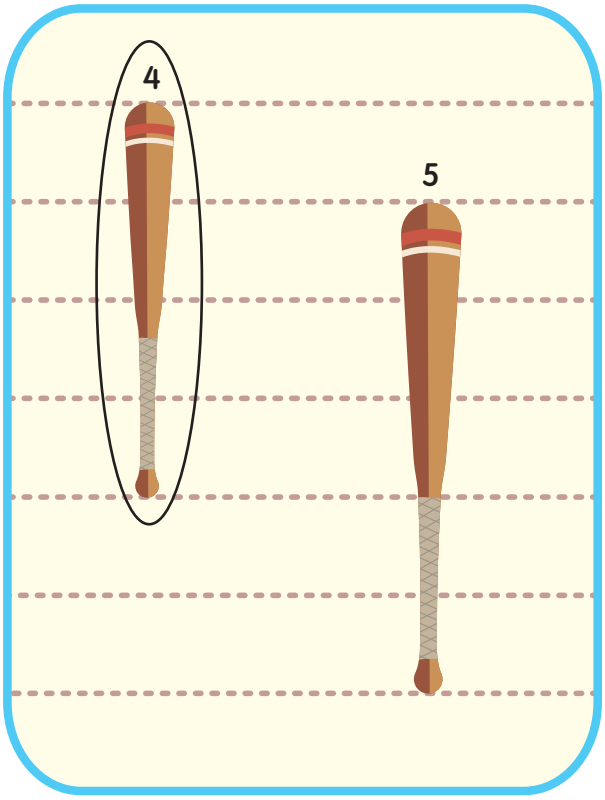

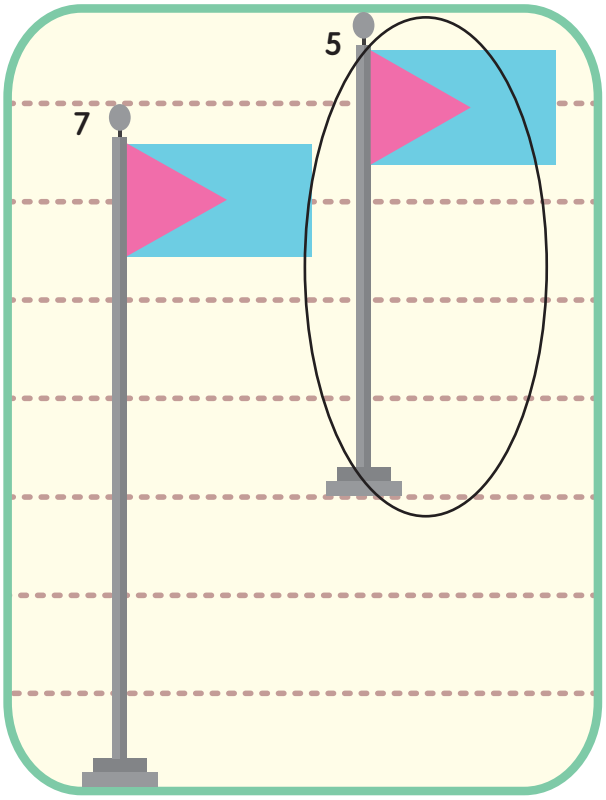

Compare each group of objects below. Circle the shorter object.

Self-Assessment

I've got it !

I need more practice.

I'm confused.

EXERCISE 3

Date: _____

Compare each group of objects below. Circle the shortest object.

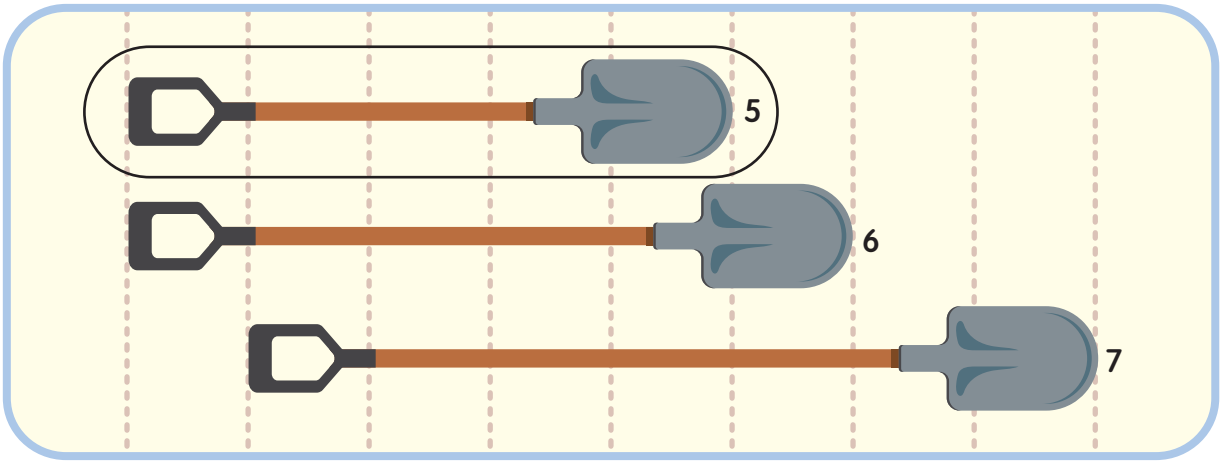

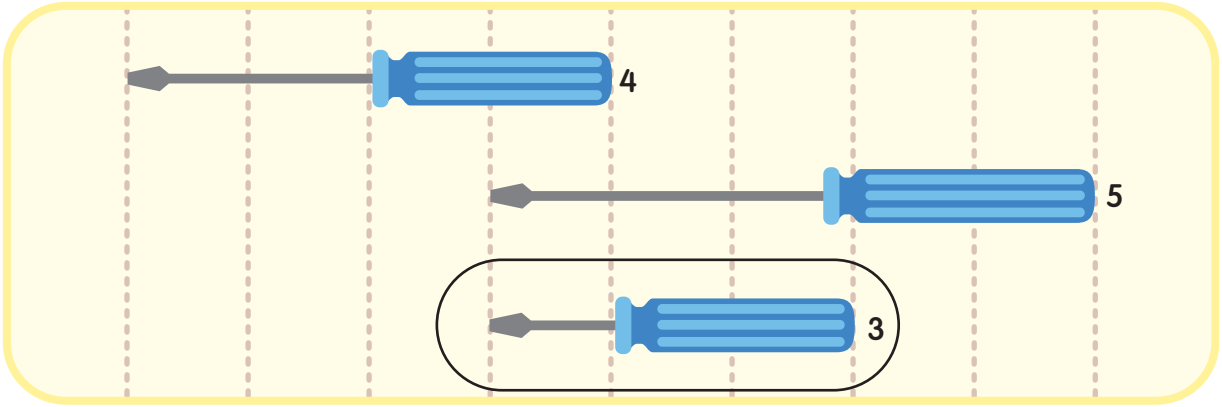

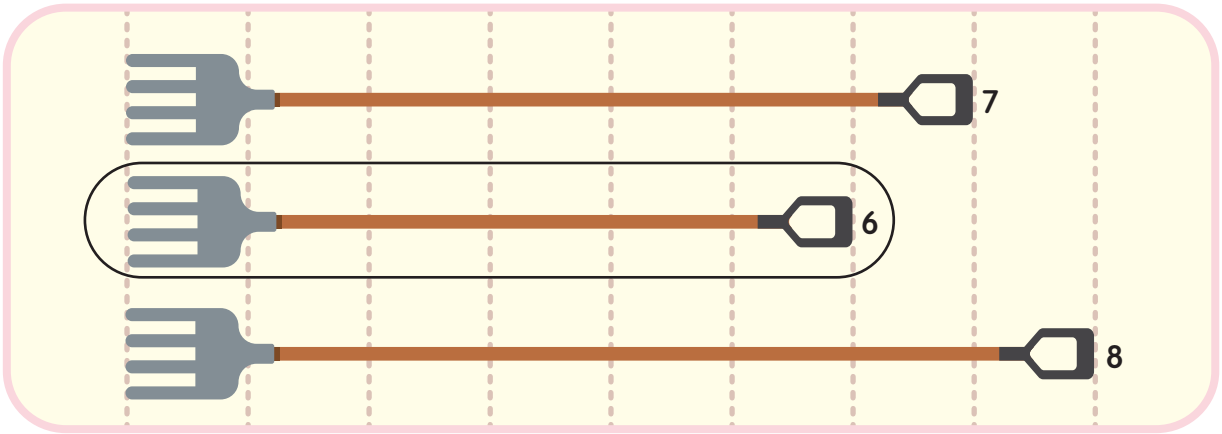

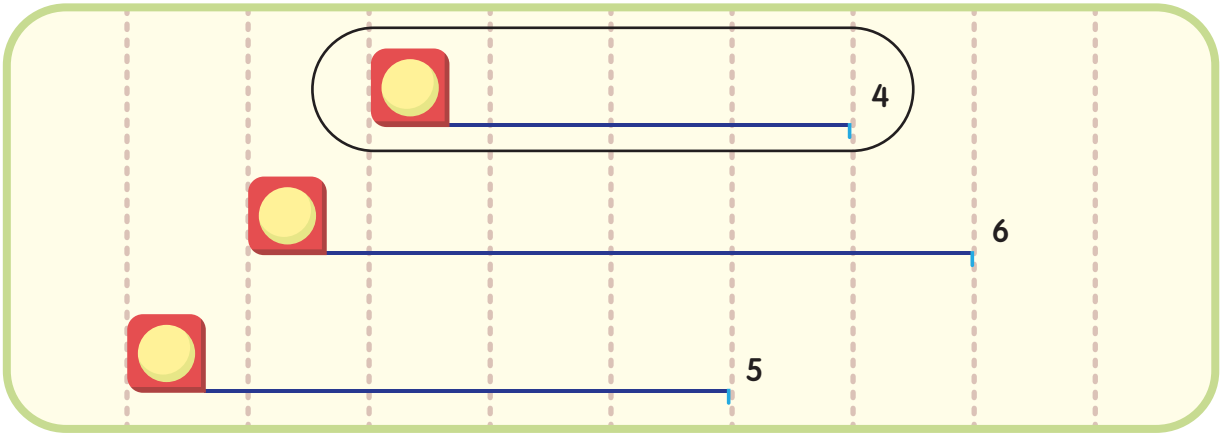

Self-Assessment ✓

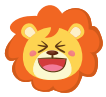

I've got it !

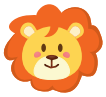

I need more practice.

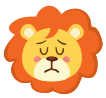

I'm confused.

EXERCISE 4

Date: _____

Compare each group of objects below. Circle the longest object.

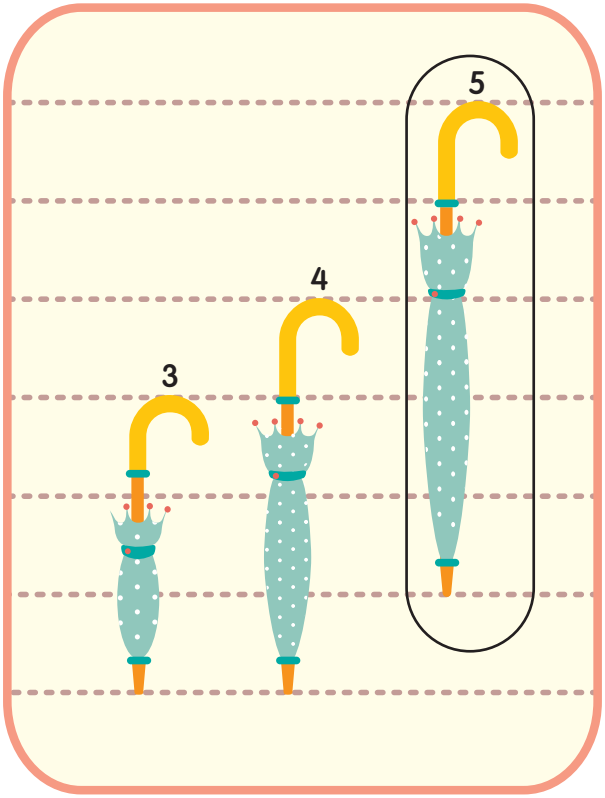

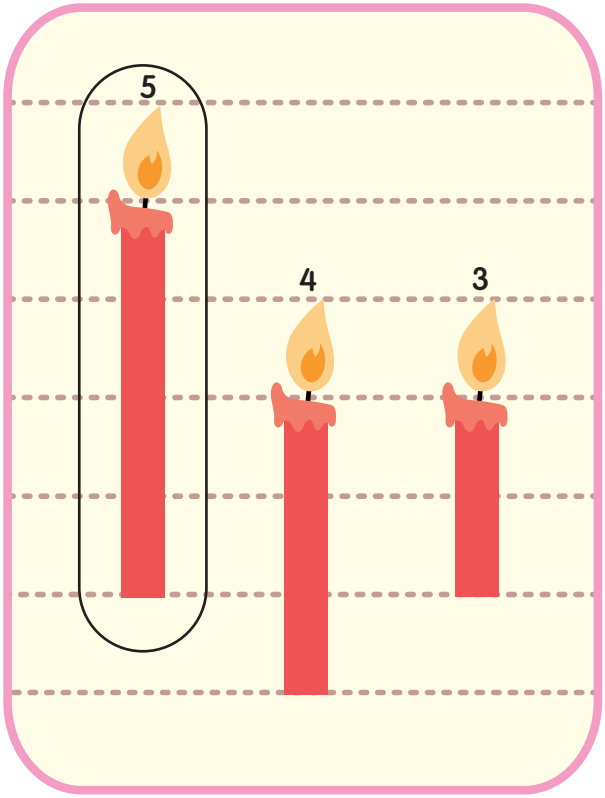

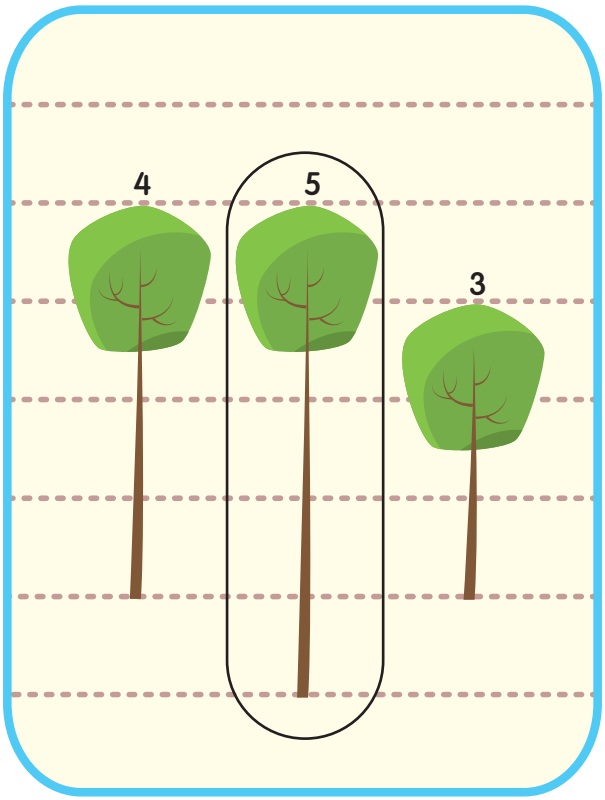

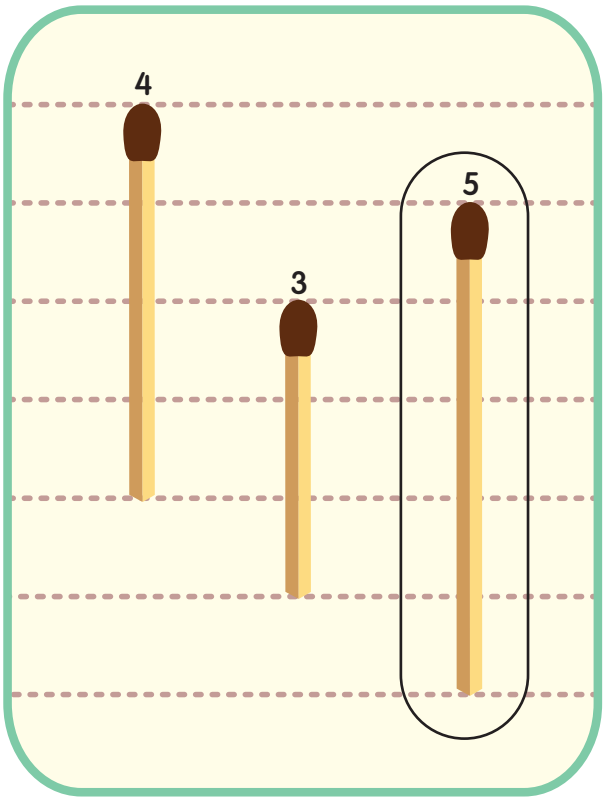

Self-Assessment

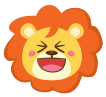

I've got it !

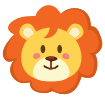

I need more practice.

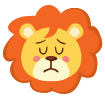

I'm confused.

EXERCISE 5

Date: _____

Count. Then, fill in each blank with the correct answer.

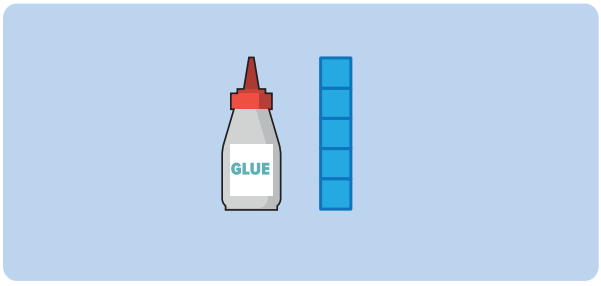

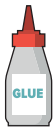

= 5 ■

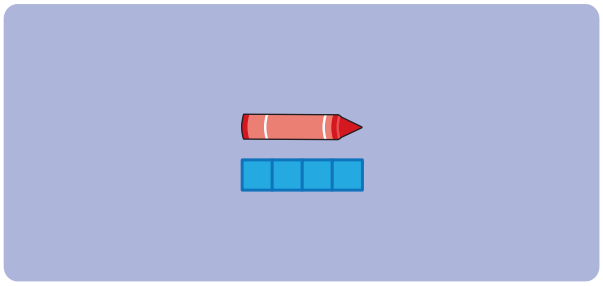

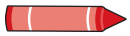

= 4 ■

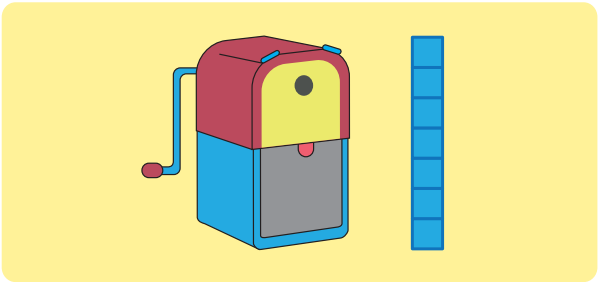

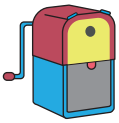

= 7 ■

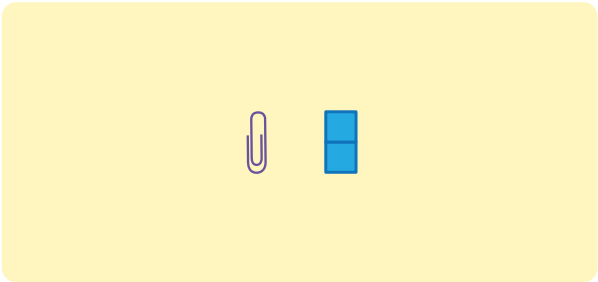

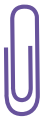

= 2 ■

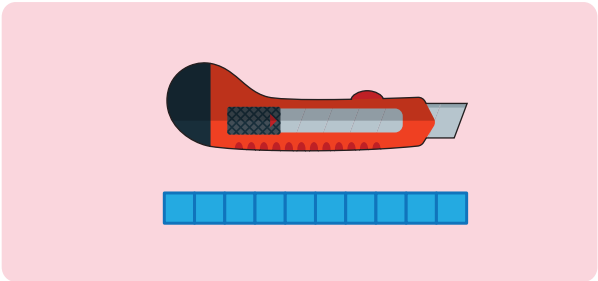

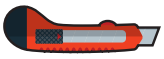

= 10 ■

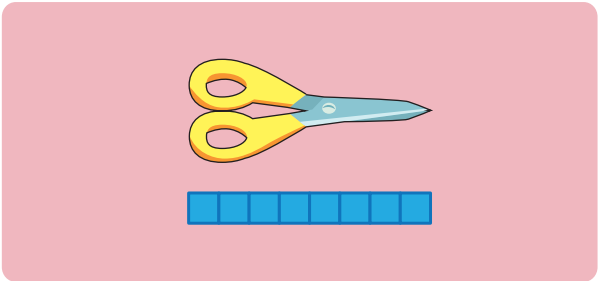

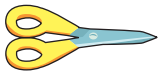

= 8 ■

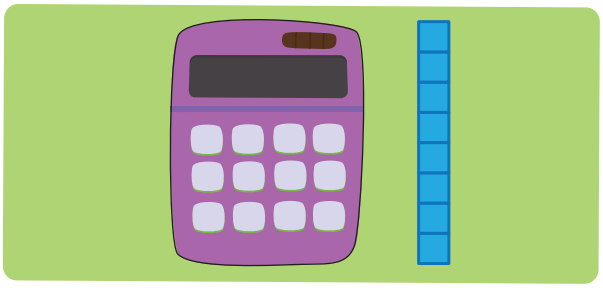

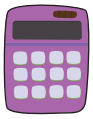

= 8 ■

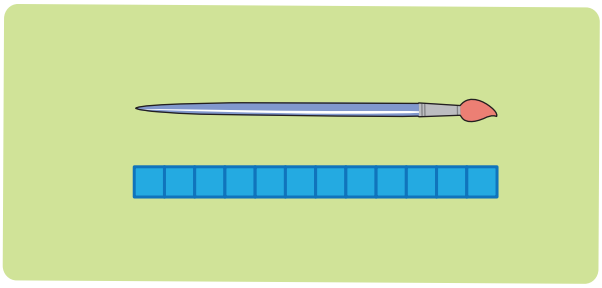

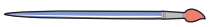

= 12 ■

Self-Assessment ✓

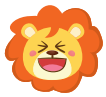

I've got it !

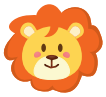

I need more practice.

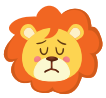

I'm confused.

EXERCISE 6

Date: _____

Fill in the blanks with the correct answers. 1 stands for 1 unit.

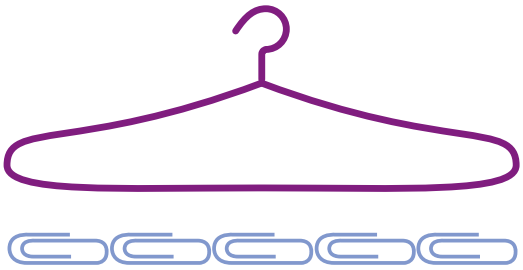

The 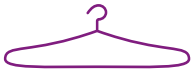 is 5 long.

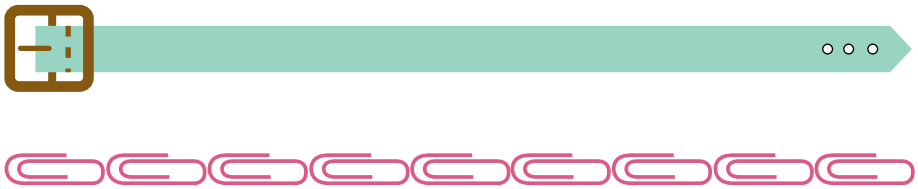

The 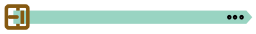 is 9 long.

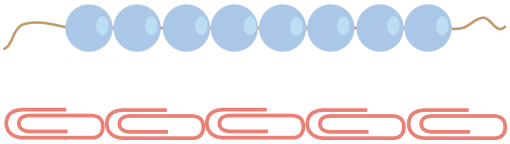

The 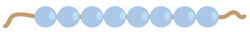 is 5 long.

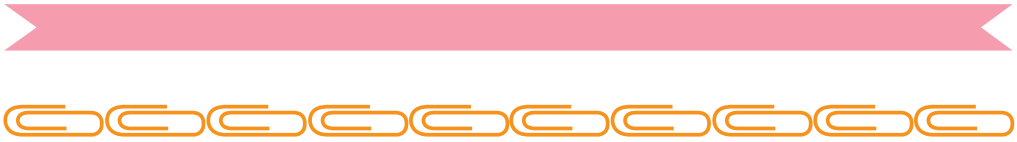

The 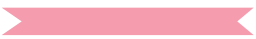 is 10 long.

Self-Assessment

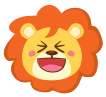

I've got it !

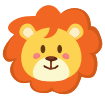

I need more practice.

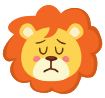

I'm confused.

EXERCISE 7

Date: _____

Fill in the blanks with "longer" or "shorter".

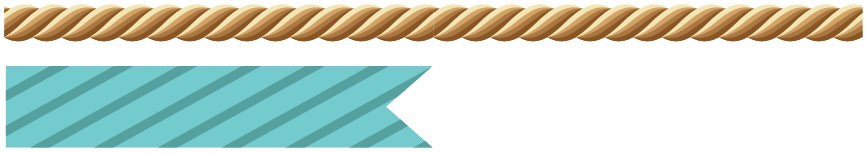

The rope is ___longer___ than the ribbon.

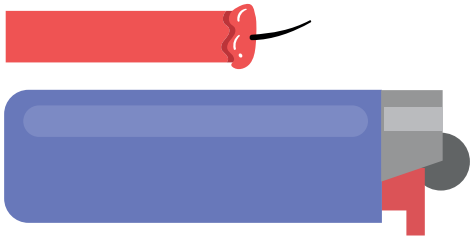

The lighter is ___longer___ than the candle.

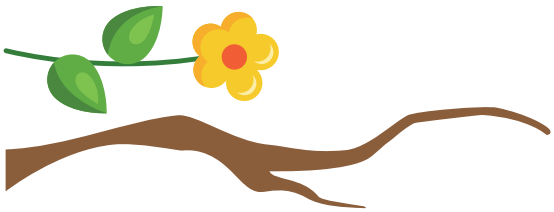

The flower is ___shorter___ than the twig.

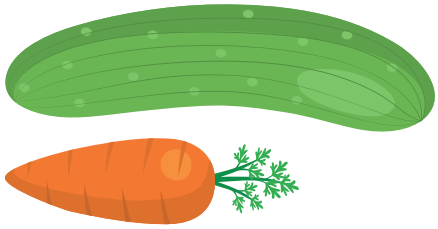

The cucumber is ___longer___ than the carrot.

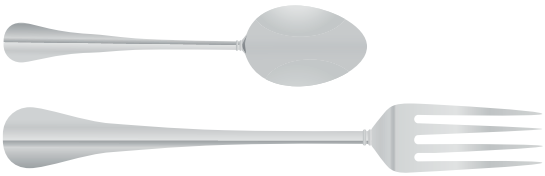

The teaspoon is ___shorter___ than the fork.

Self-Assessment

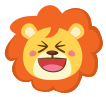

I've got it !

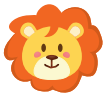

I need more practice.

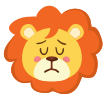

I'm confused.

EXERCISE 8

Date: _____

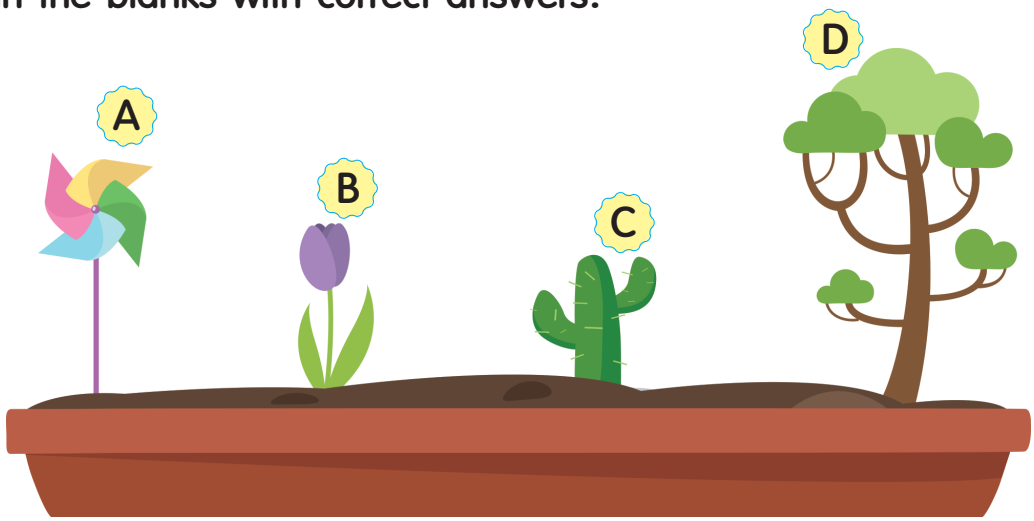

Fill in the blanks with correct answers.

1. ___D___ is the tallest.
2. ___C___ is the shortest.
3. ___B___ is taller than C but shorter than A.
4. ___A___ is shorter than D but taller than B.

Self-Assessment

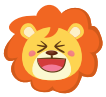
I've got it !

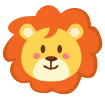
I need more practice.

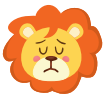
I'm confused.

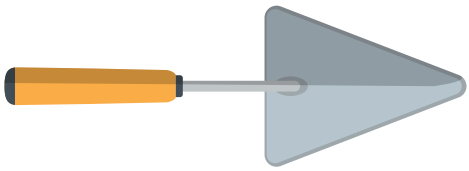
A

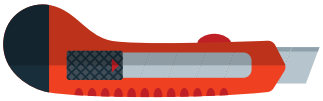
B

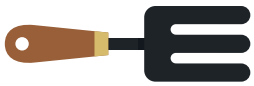
C

1. ___A___ is the longest.
2. ___C___ is the shortest.
3. ___A___ is longer than B.
4. ___C___ is shorter than B.

EXERCISE 9

Date: _____

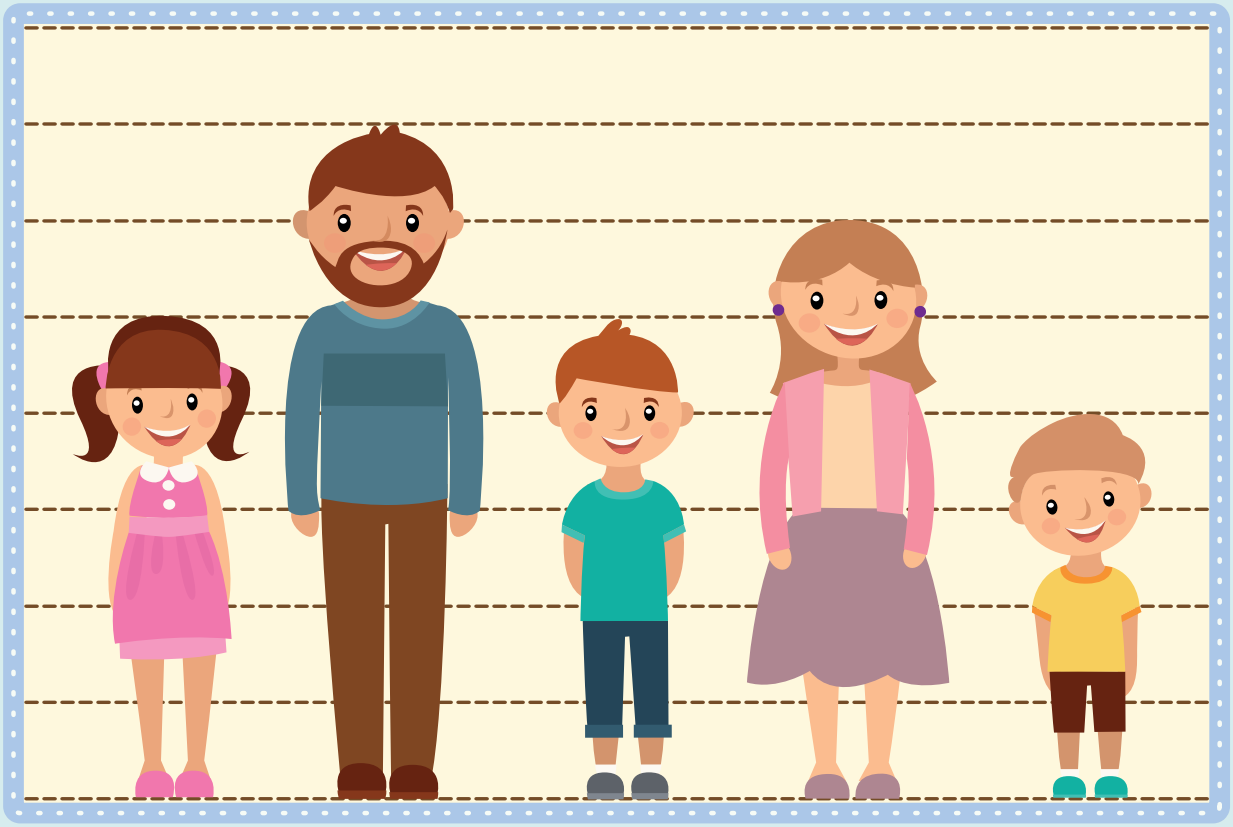

Look at the picture below carefully. Then, complete the sentences.

A B C D E

1. [B] is the tallest.

2. [E] is the shortest.

3. [A] and [C] are of the same height.

4. Rearrange the height of these family members from the shortest to the tallest. Fill in the blanks with the correct letters.

[E], [C], [D], [B].

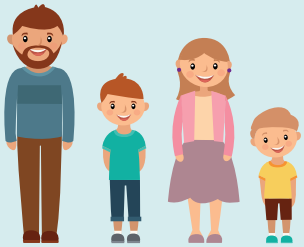

Self-Assessment

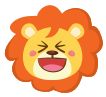

I've got it !

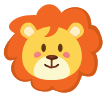

I need more practice.

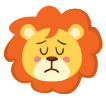

I'm confused.

EXERCISE 10

Date: _____

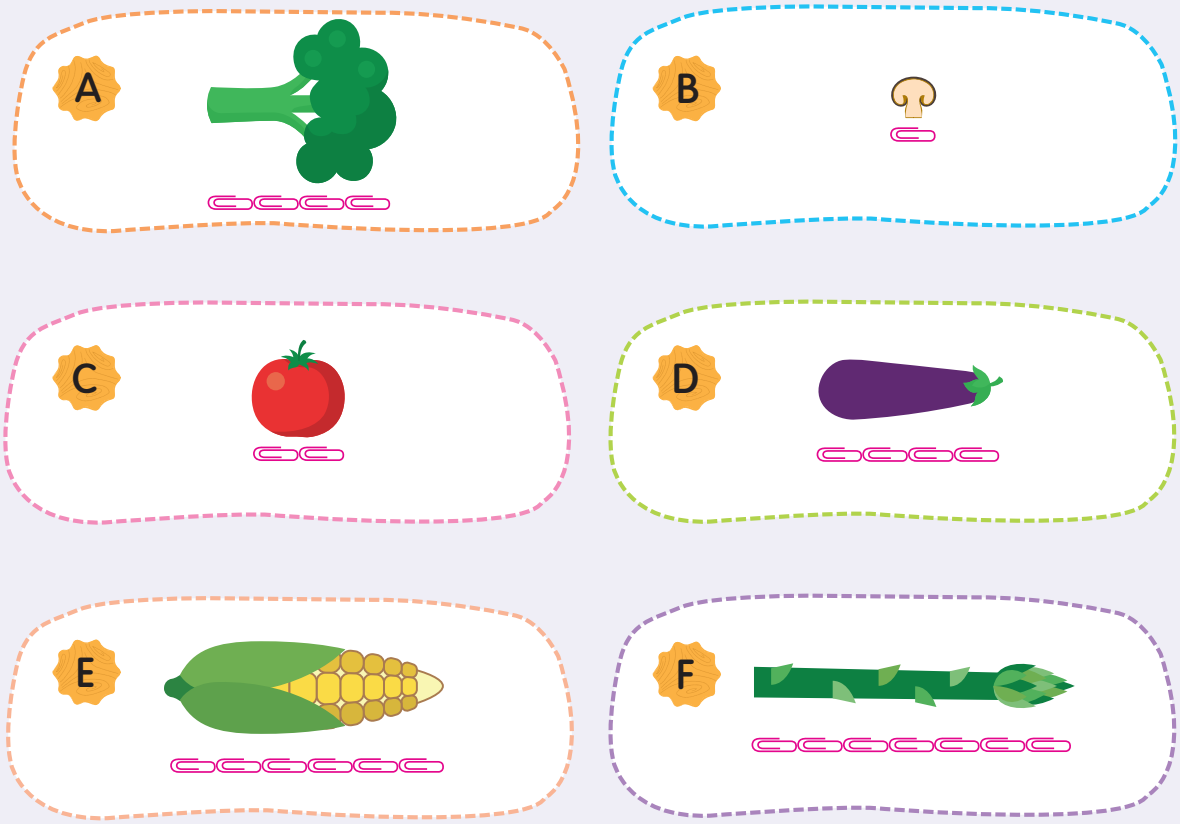

Look at the pictures below carefully. Then, complete the sentences.

1. [B] is the shortest.
2. [F] is the longest.
3. [A] and [D] are of the same length.
4. [B] is shorter than C.
5. [E] is longer than D but shorter than F.

Self-Assessment

I've got it !

I need more practice.

I'm confused.

EXERCISE 11

Date: _____

Fill in the blanks with the correct answers.

A

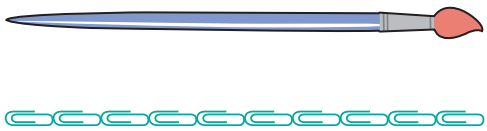

B

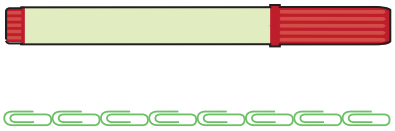

C

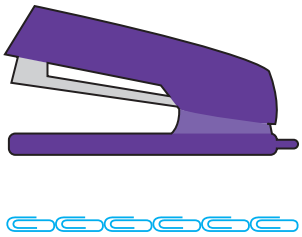

D

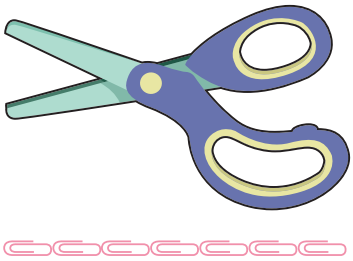

1. [A] is the longest.
2. [C] is the shortest.
3. The length of 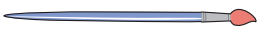 is [10] 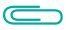 .
4. The length of 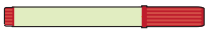 is [8] 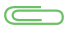 .
5. [B] is longer than D but shorter than A.
6. [D] is shorter than B but longer than C.
7. Arrange the four objects in order, from the shortest to the longest. Fill in the blanks with the correct letters.

   [C], [D], [B], [A].

Self-Assessment

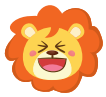

I've got it !

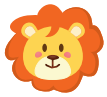

I need more practice.

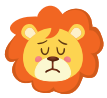

I'm confused.

Mass

EXERCISE 1

Date: _____

Compare each group of objects below. Circle the heavier object.

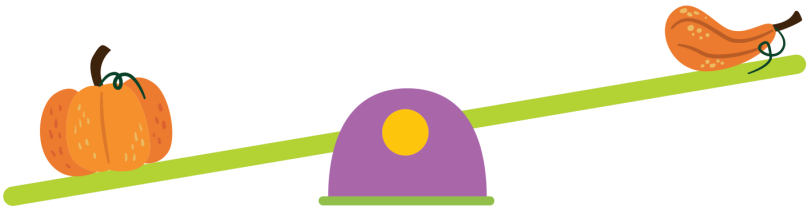

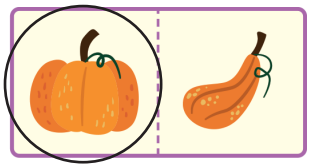

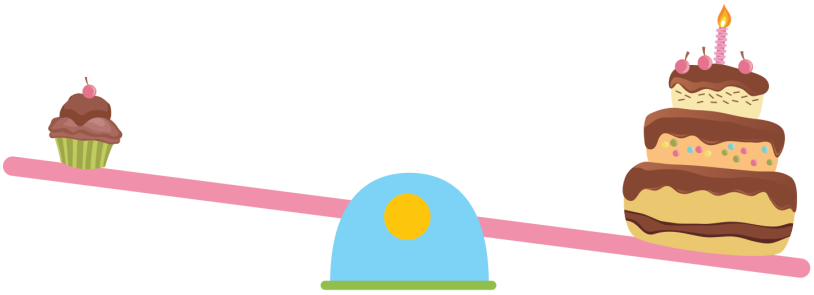

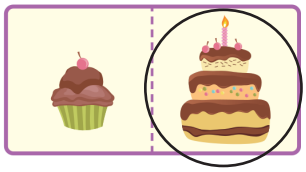

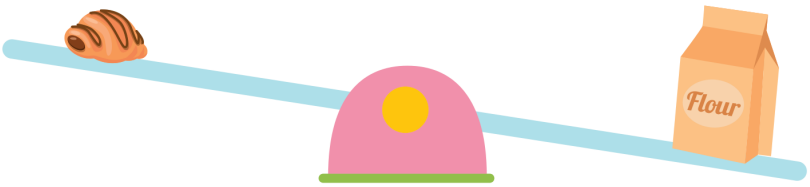

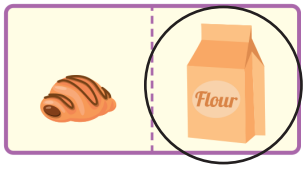

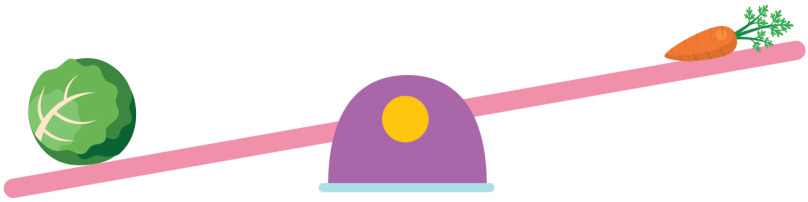

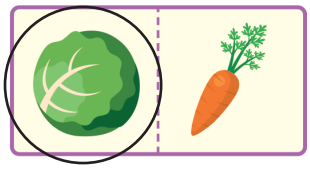

Self-Assessment ✓

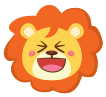

I've got it !

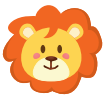

I need more practice.

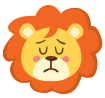

I'm confused.

EXERCISE 2

Date: _____

Compare each group of objects below. Circle the lighter object.

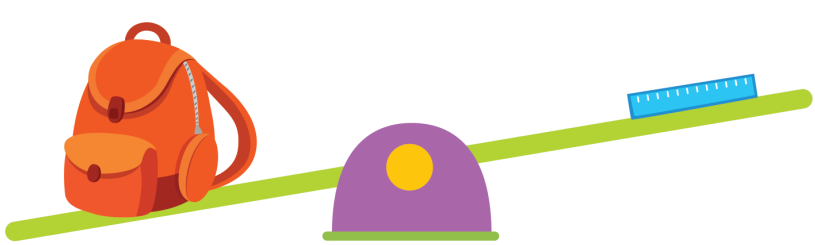

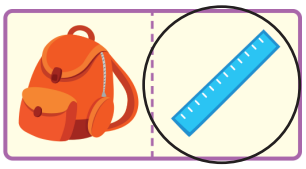

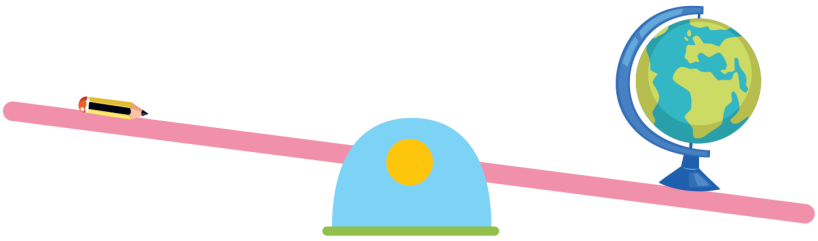

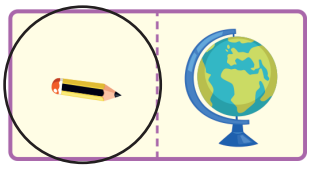

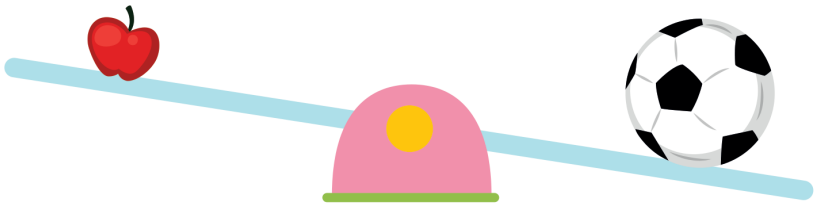

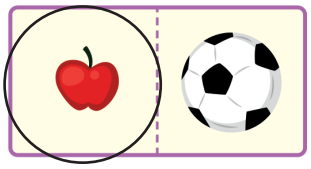

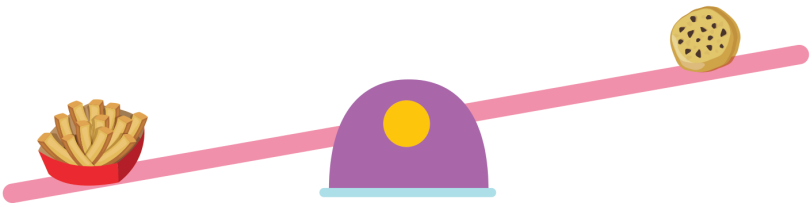

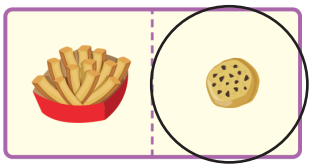

Self-Assessment ✓

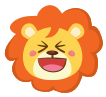

I've got it !

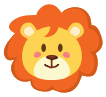

I need more practice.

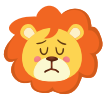

I'm confused.

EXERCISE 3

Date: _____

Look at each of the pictures below. Who is heavier? Circle.

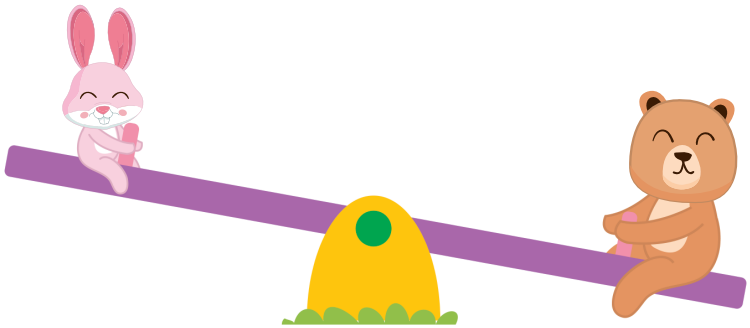

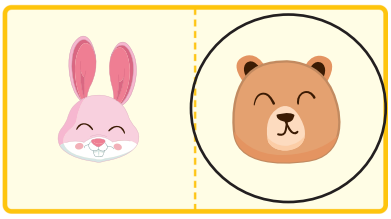

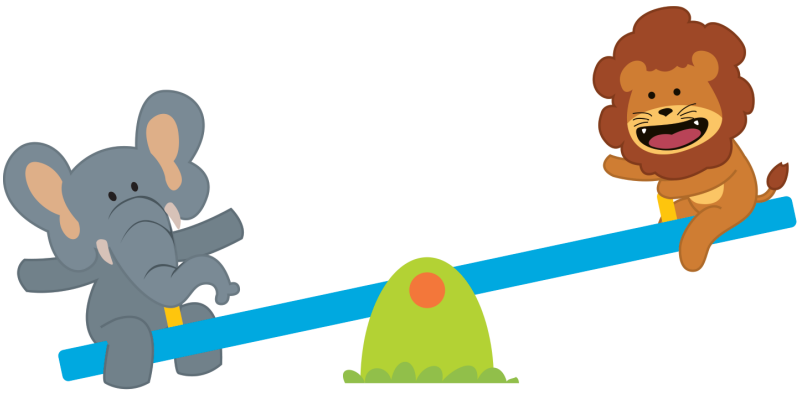

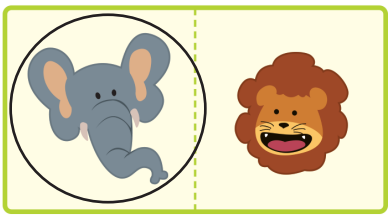

Self-Assessment

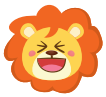

I've got it !

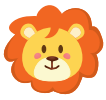

I need more practice.

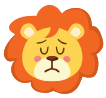

I'm confused.

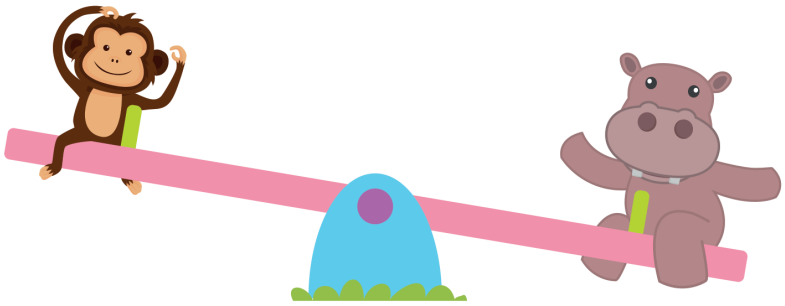

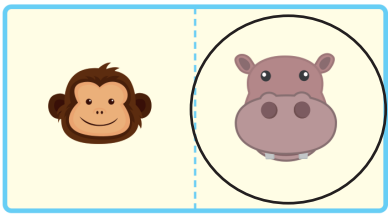

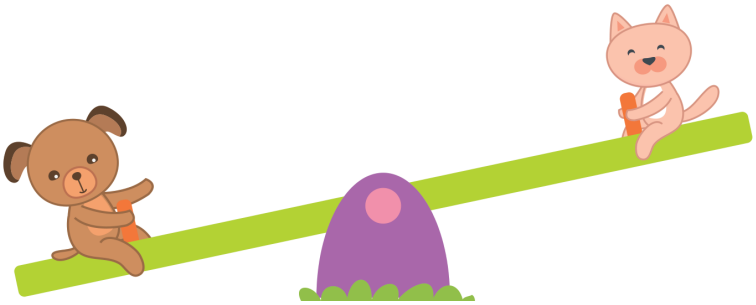

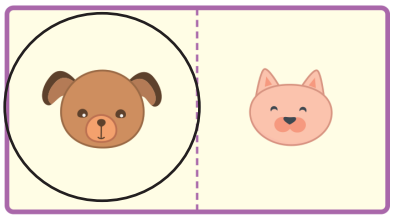

EXERCISE 4

Date: _____

Look at each of the pictures below. Who is lighter? Circle.

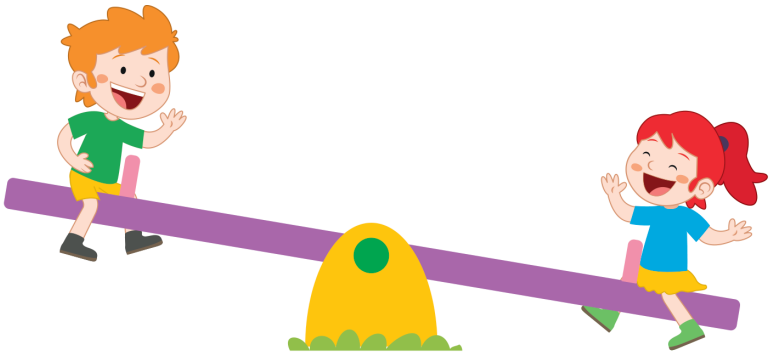

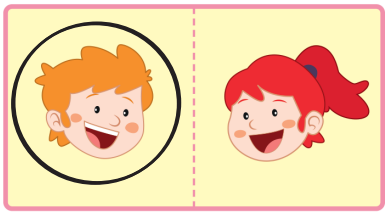

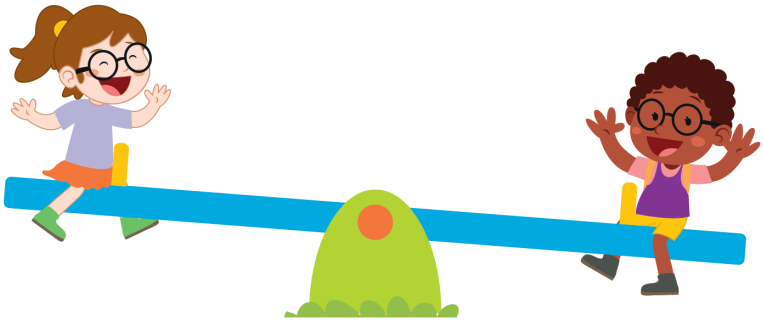

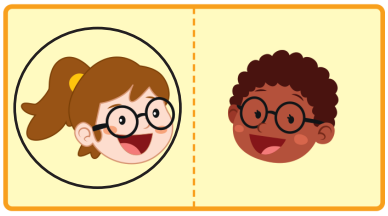

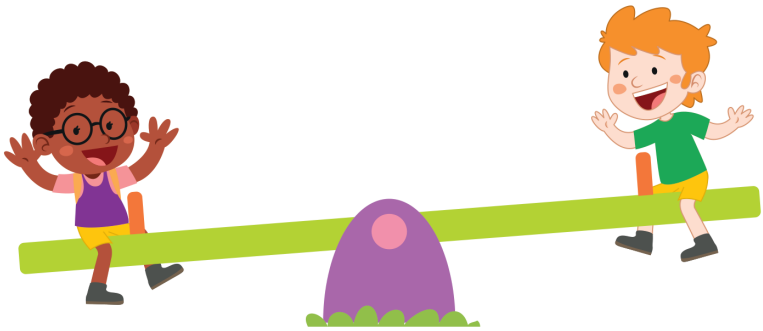

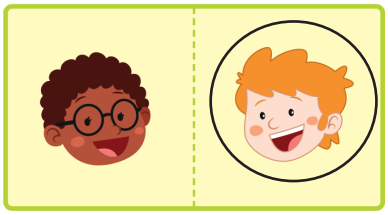

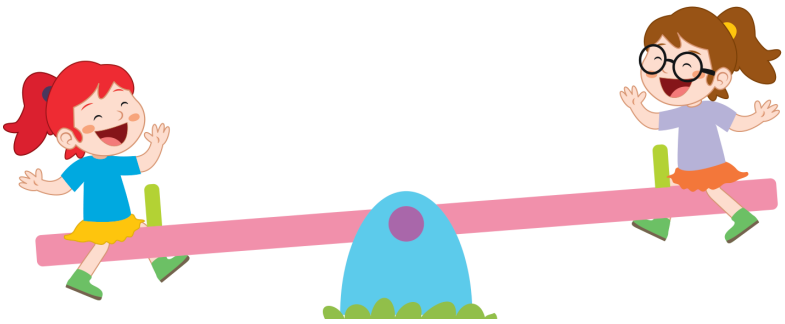

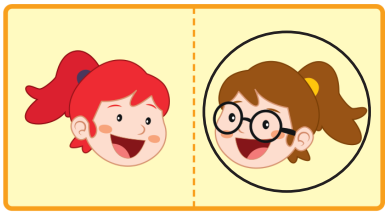

Self-Assessment ✓

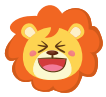

I've got it !

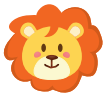

I need more practice.

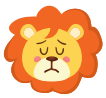

I'm confused.

EXERCISE 5

Date: _____

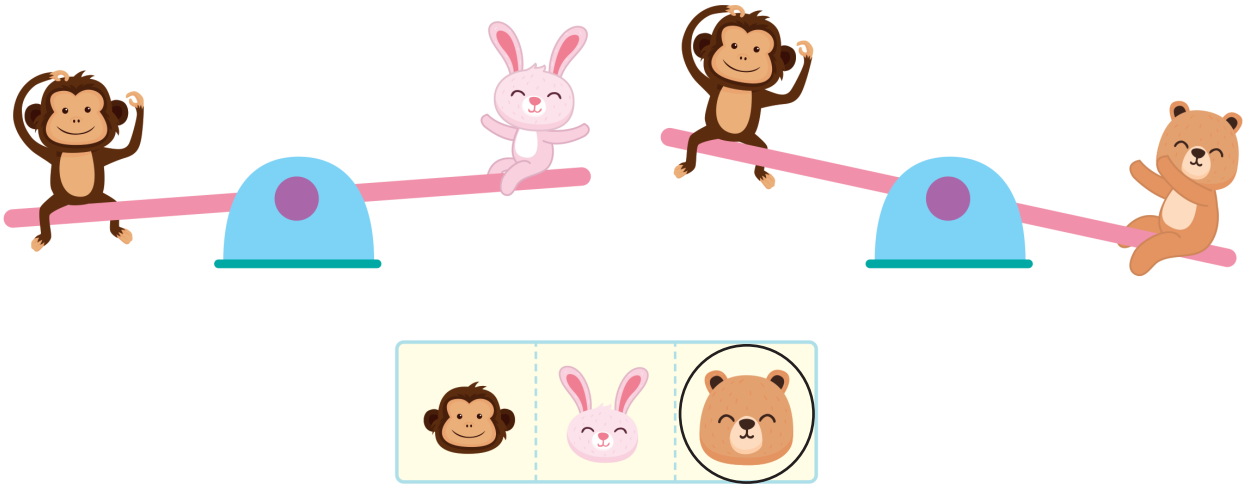

Look at each group of pictures carefully. Who is the heaviest? Circle.

EXERCISE 6

Date: _____

Look at each group of pictures carefully. Which is the lightest? Circle.

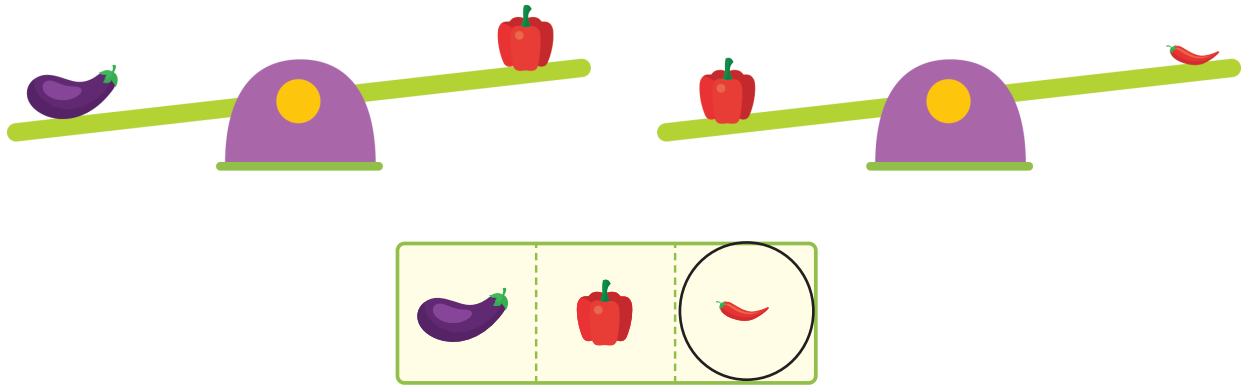

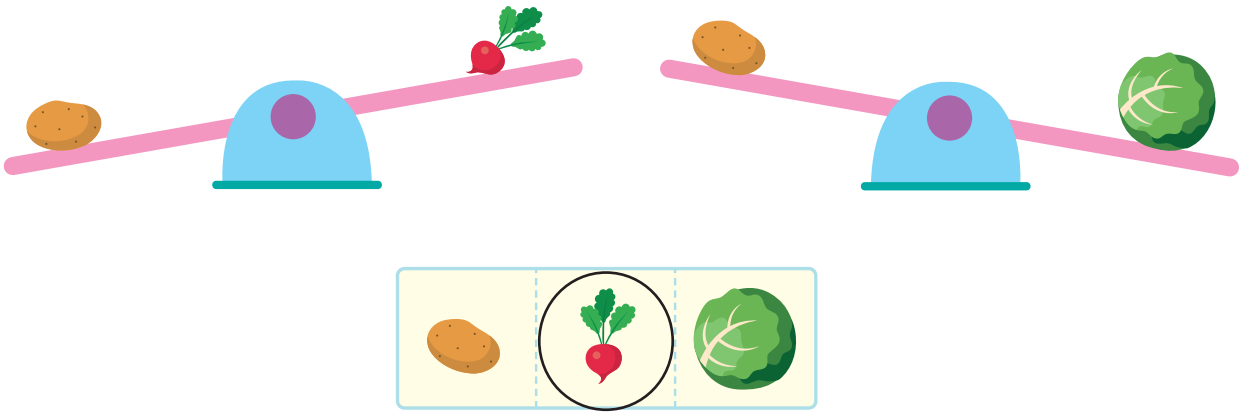

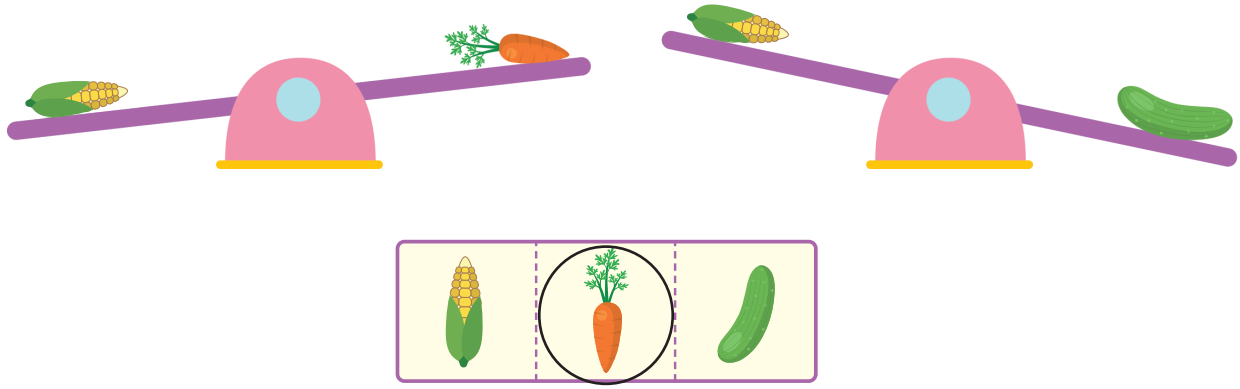

Self-Assessment

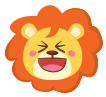

I've got it !

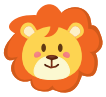

I need more practice.

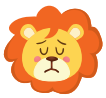

I'm confused.

EXERCISE 7

Date: _____

Count. Then, fill in each blank with the correct answer.

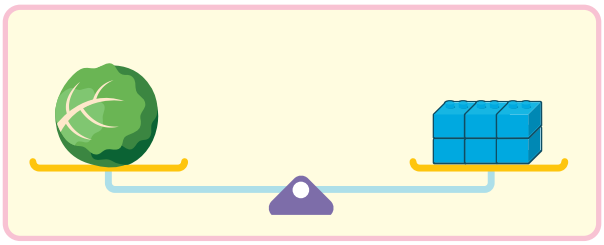

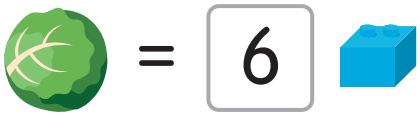

= 6

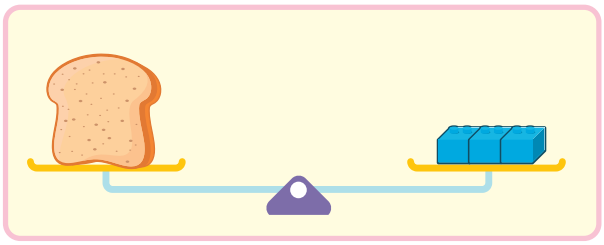

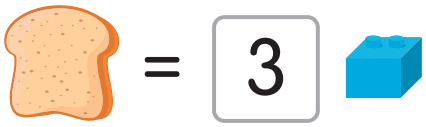

= 3

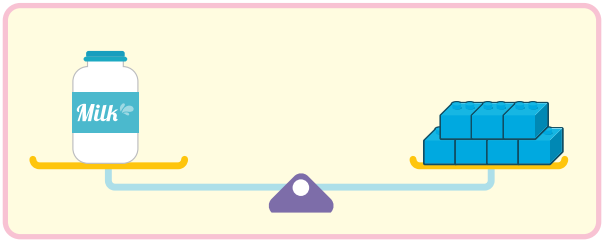

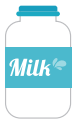

= 7

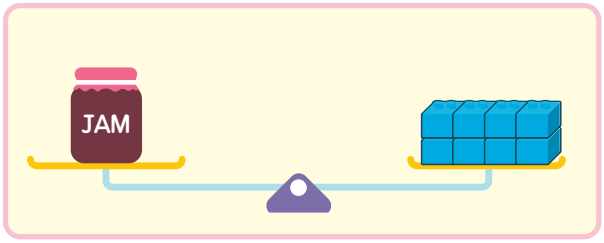

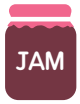

= 8

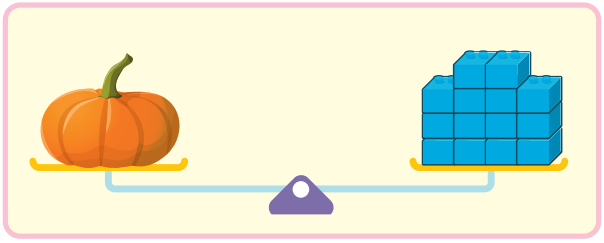

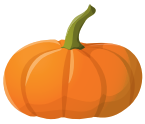

= 14

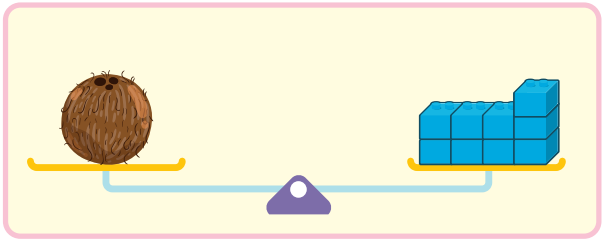

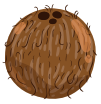

= 9

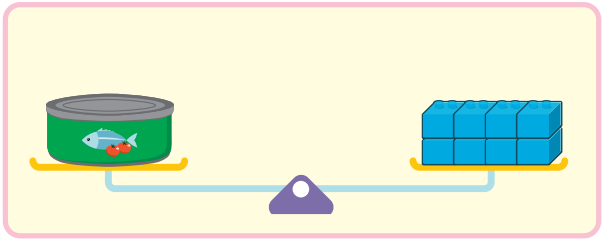

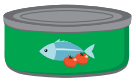

= 8

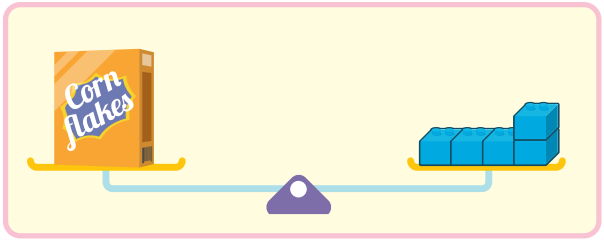

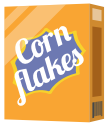

= 5

Self-Assessment

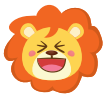

I've got it !

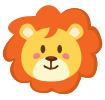

I need more practice.

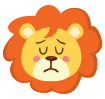

I'm confused.

EXERCISE 8

Date: _____

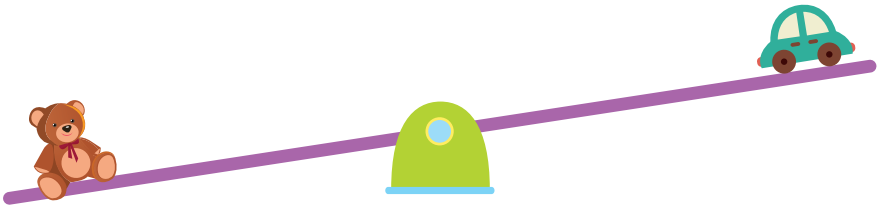

Fill in the blanks with "lighter" or "heavier".

1. The teddy bear is ___heavier___ than the toy car.

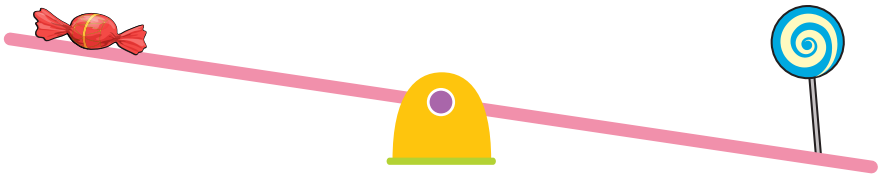

2. The lollipop is ___heavier___ than the sweet.

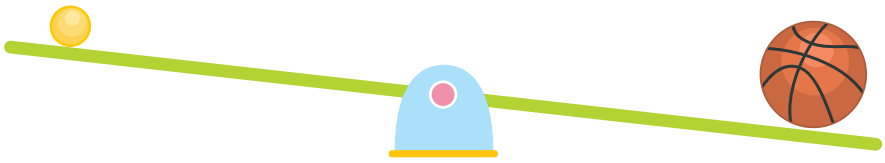

3. The ping pong ball is ___lighter___ than the basketball.

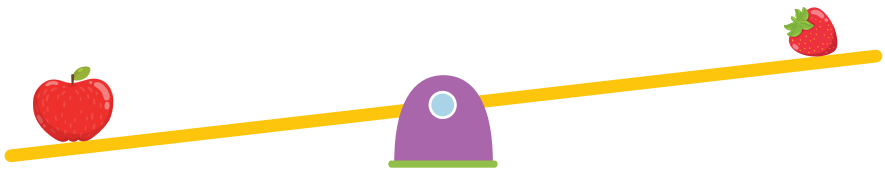

4. The strawberry is ___lighter___ than the apple.

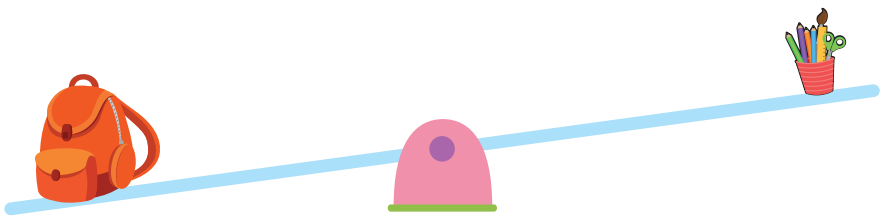

5. The pen holder is ___lighter___ than the school bag.

Self-Assessment

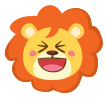

I've got it !

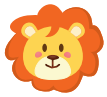

I need more practice.

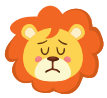

I'm confused.

EXERCISE 9

Date: _____

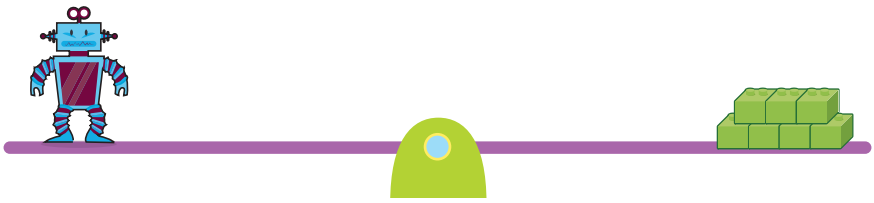

Fill in the blanks with the correct answers. Each stands for 1 unit.

1.

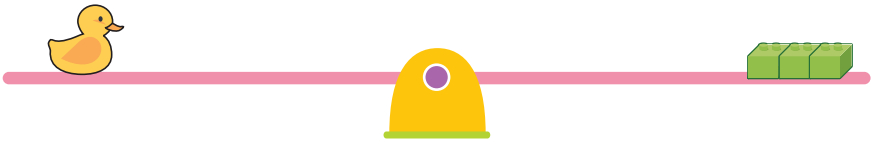

The mass of the toy robot is about ___7___ units.

2.

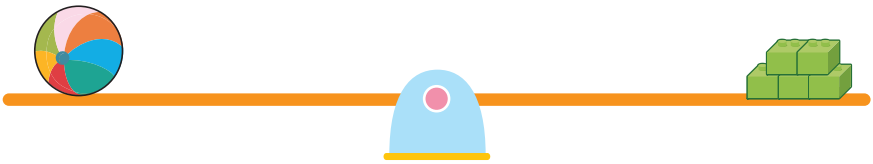

The mass of the rubber duck is about ___3___ units.

3.

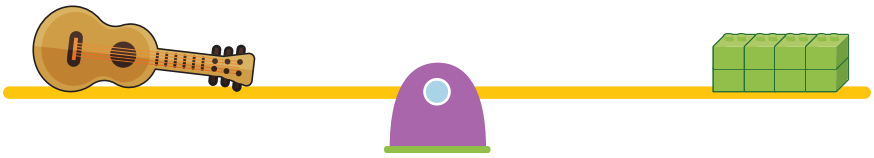

The mass of the beach ball is about ___5___ units.

4.

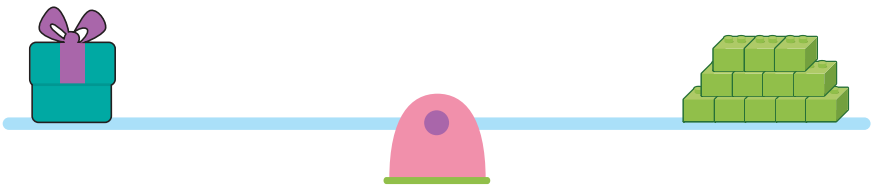

The mass of the guitar is about ___8___ units.

5. The mass of the gift box is about ___12___ units.

Self-Assessment

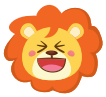

I've got it !

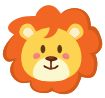

I need more practice.

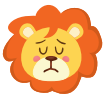

I'm confused.

EXERCISE 10

Date: _____

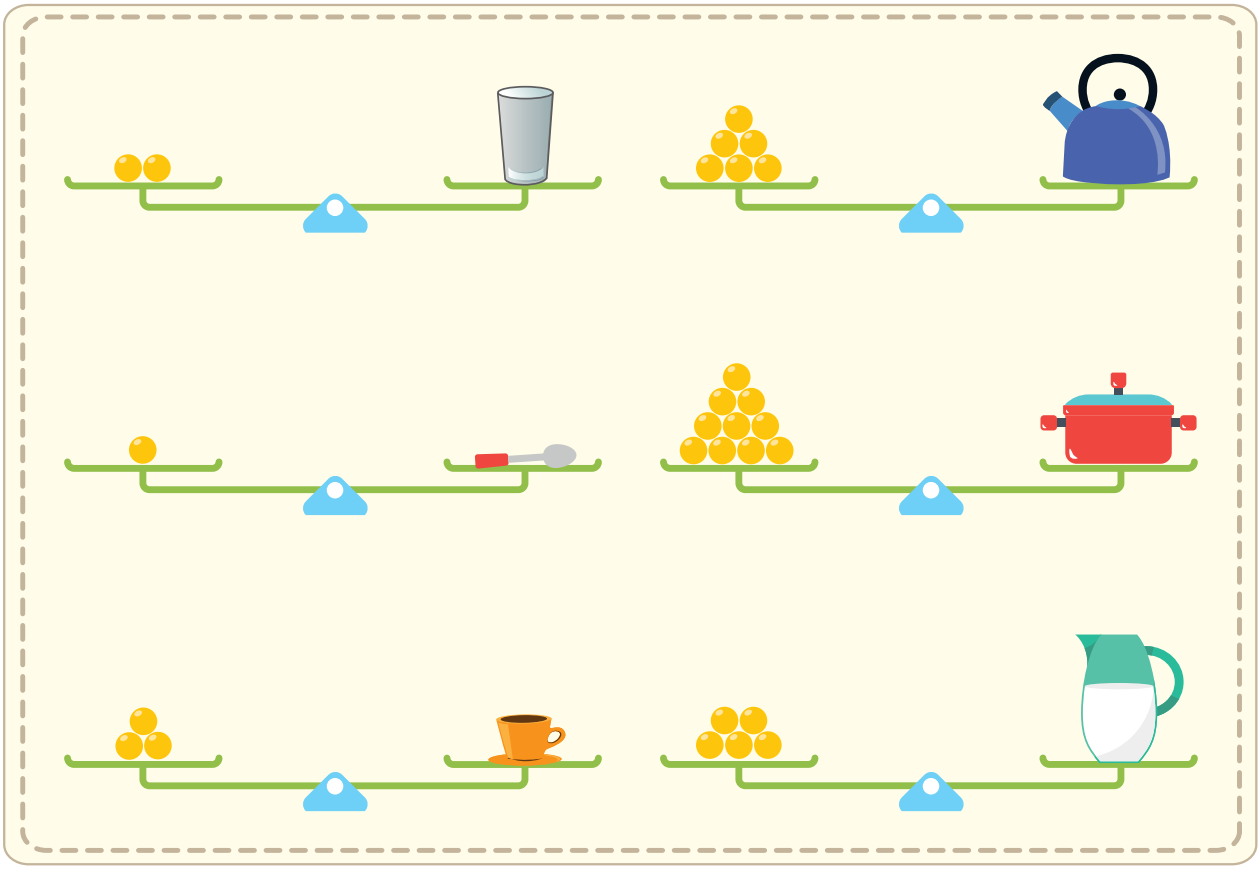

Look at the picture below carefully. Then, complete the sentences.

1. The 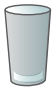 is heavier than the 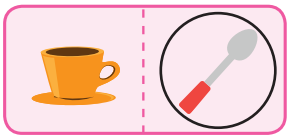 .

2. The 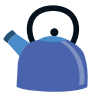 is lighter than the 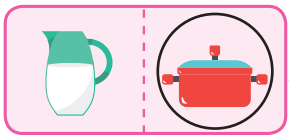 .

3. The 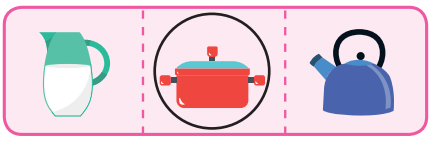 is the heaviest.

4. The 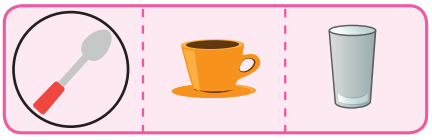 is the lightest.

5. Arrange the objects in order, from the heaviest to the lightest. Write the numbers 1–6 in the boxes.

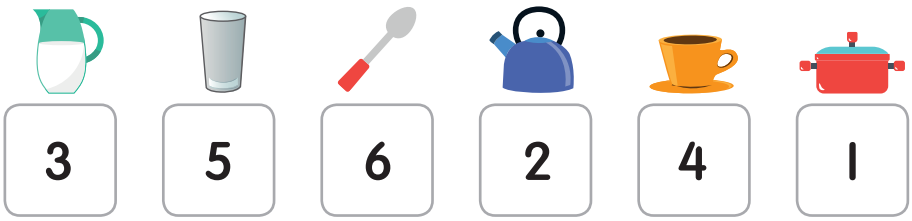

Self-Assessment

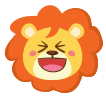
I've got it !

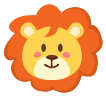
I need more practice.

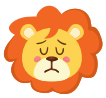
I'm confused.

Volume

EXERCISE 1

Date: _____

Circle the container that contains more liquid.

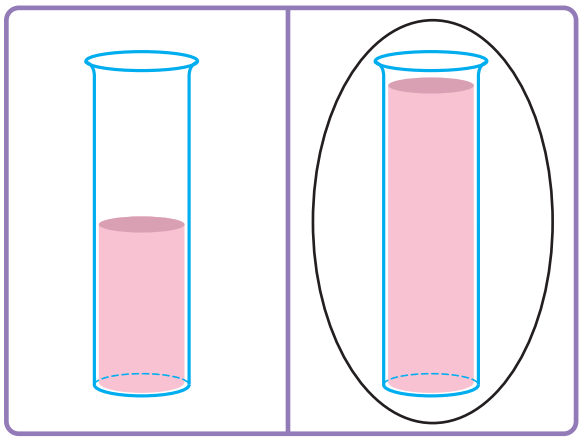

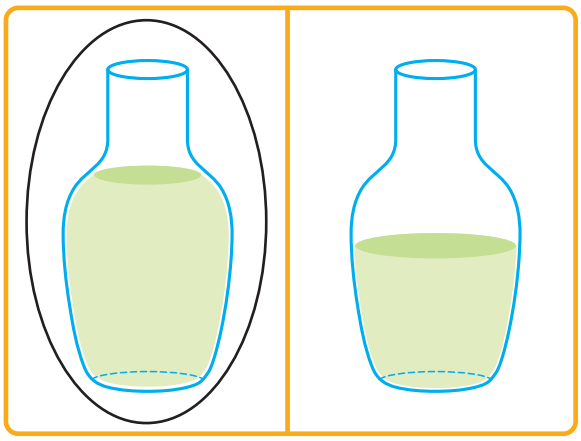

Self-Assessment

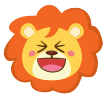

I've got it !

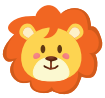

I need more practice.

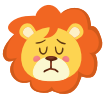

I'm confused.

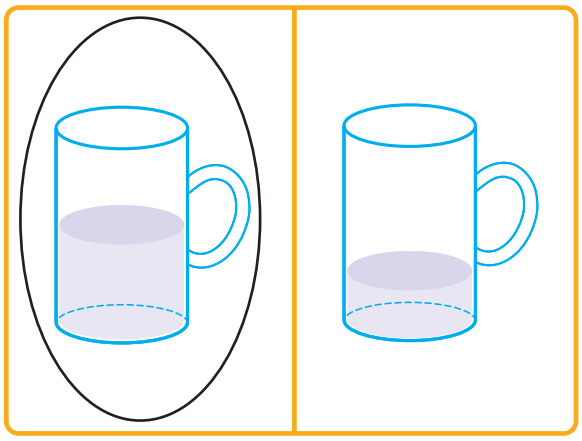

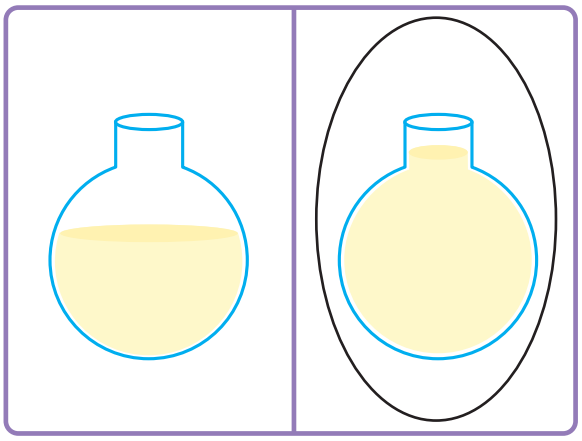

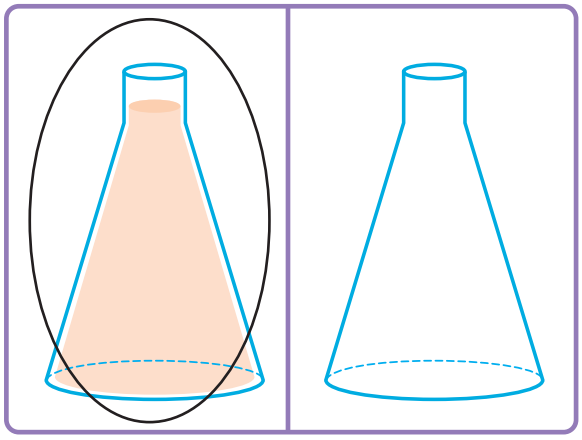

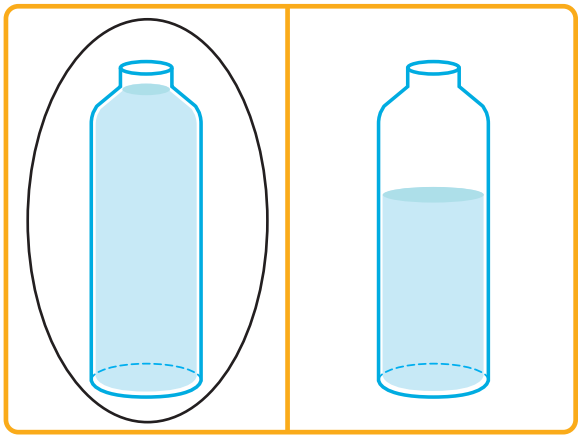

EXERCISE 2

Date: _____

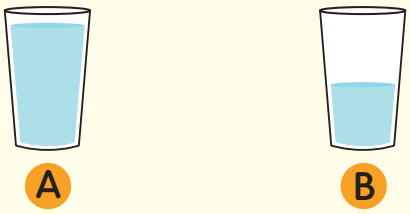

Fill in the blanks with "more" or "less".

A has ___more___ water than B.

B has ___less___ water than A.

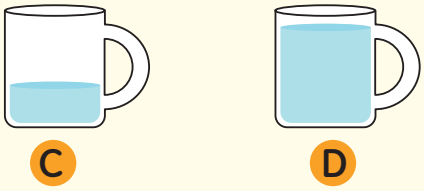

C has ___less___ water than D.

D has ___more___ water than C.

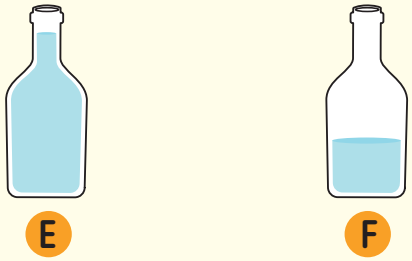

E has ___more___ water than F.

F has ___less___ water than E.

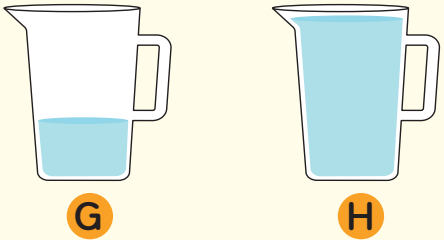

G has ___less___ water than H.

H has ___more___ water than G.

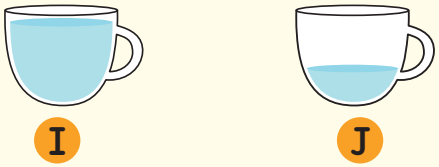

I has ___more___ water than J.

J has ___less___ water than I.

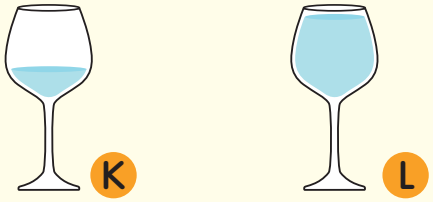

K has ___less___ water than L.

L has ___more___ water than K.

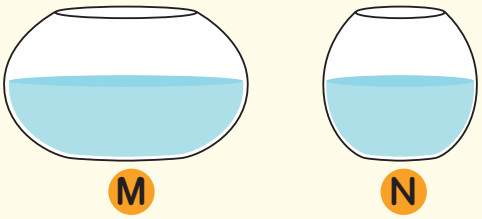

M has ___more___ water than N.

N has ___less___ water than M.

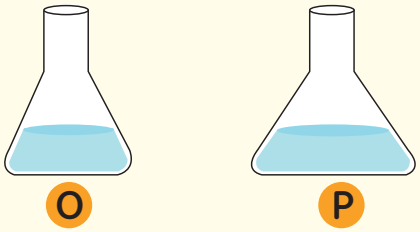

O has ___less___ water than P.

P has ___more___ water than O.

Self-Assessment ✓

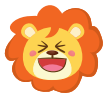

I've got it !

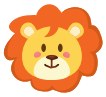

I need more practice.

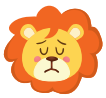

I'm confused.

EXERCISE 3

Date: _____

Fill in the blanks with the correct answers.

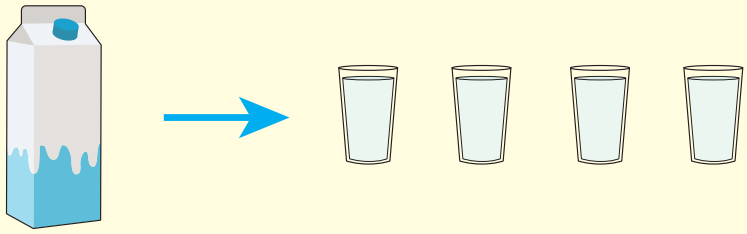

The milk in the milk carton fills up ___4___ 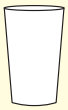 .

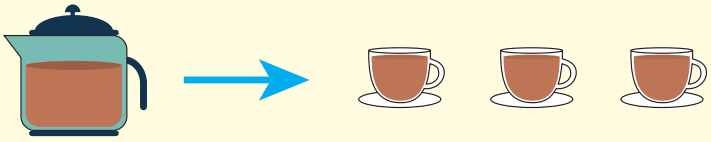

The coffee in the kettle fills up ___3___ 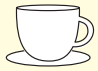 .

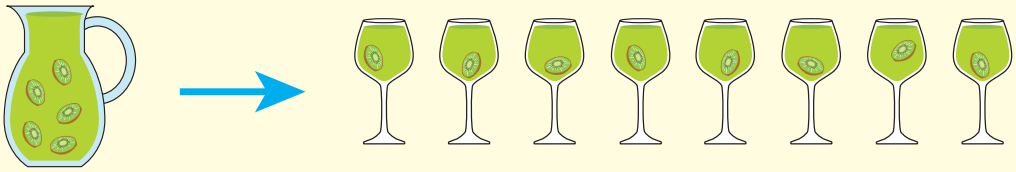

The juice in the jug fills up ___8___ 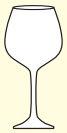 .

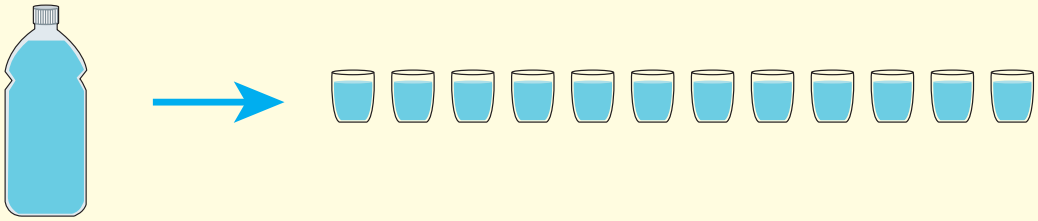

The water in the water bottle fills up ___12___ 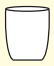 .

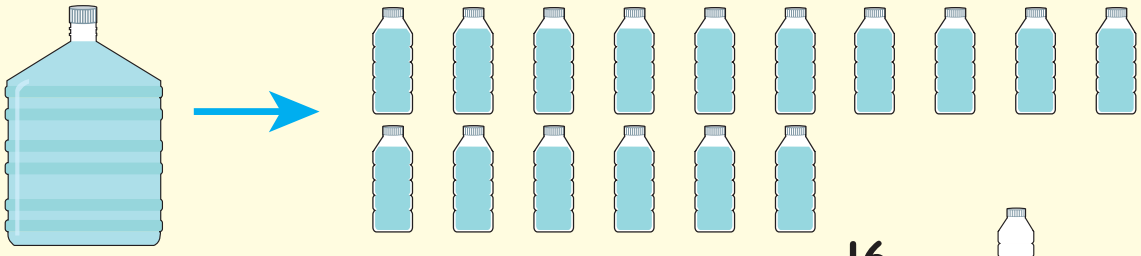

The water in the water barrel fills up ___16___ 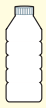 .

Self-Assessment

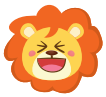

I've got it !

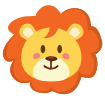

I need more practice.

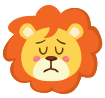

I'm confused.

EXERCISE 4

Date: _____

Compare each group of pictures carefully. Then, circle the correct answer.

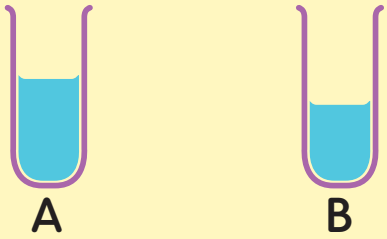

A holds (more) / less water than B.

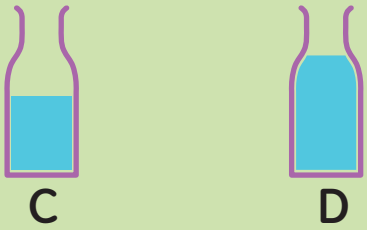

D holds (more) / less water than C.

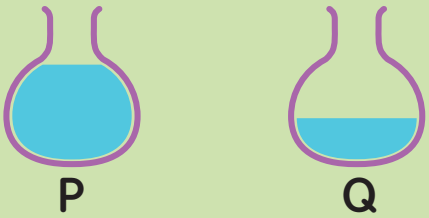

Q holds more / (less) water than P.

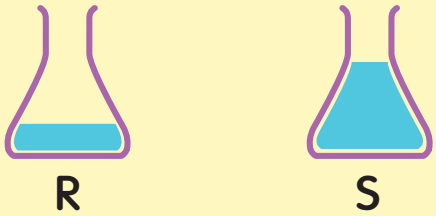

R holds more / (less) water than S.

Self-Assessment ✓

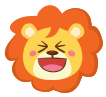

I've got it !

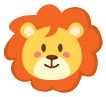

I need more practice.

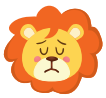

I'm confused.

Complete the sentences.

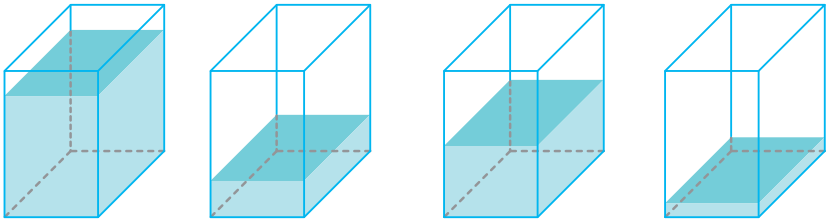

1. [A] has more water than C.

2. [D] has less water than B.

3. Arrange the containers according to the amount of water they each contain, from the least to the most.

[D], [B], [C], [A].

EXERCISE 5

Date: _____

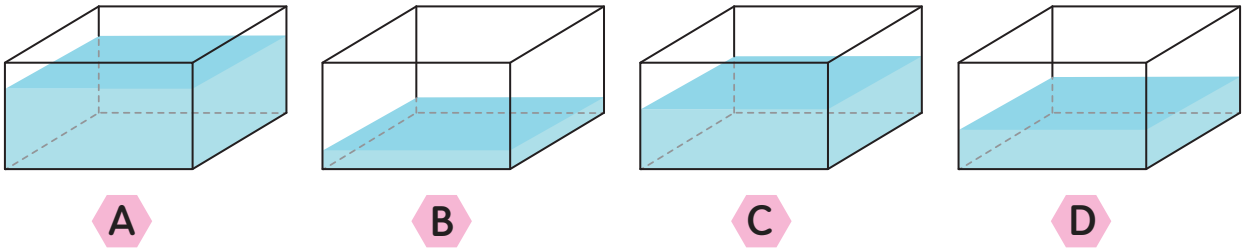

Fill in the blanks with the correct answers.

1. Container [A] has the most amount of water.
2. Container [B] has the least amount of water.
3. Container [D] has the more water than container B but less water than container C.
4. Container [C] has less water than container A but more water than container D.

Self-Assessment

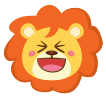
I've got it !

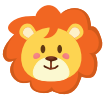
I need more practice.

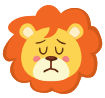
I'm confused.

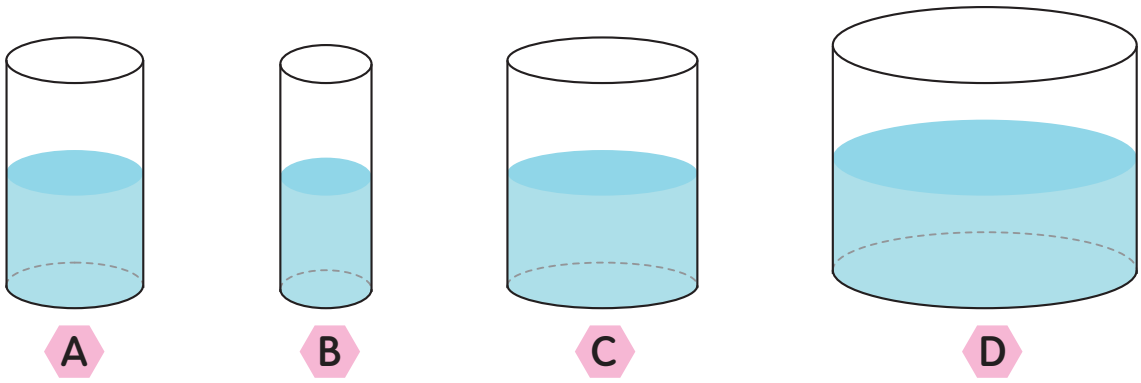

1. Container [D] has the most amount of water.
2. Container [B] has the least amount of water.
3. Arrange the four containers of water in order, from the most to the least.

[D], [C], [A], [B].